COUNT THE NUMBERS

Count the numbers using lines

Numbers	Lines
1	I
2	II
3	III
4	IIII
5	~~IIII~~

COUNT THE NUMBERS

Count the numbers using lines

Numbers	Lines
6	卌 I
7	卌 II
8	卌 III
9	卌 IIII
10	卌 卌