GREATER THAN OR LESS THAN OR EQUAL TO

We are going to learn about greater and smaller.

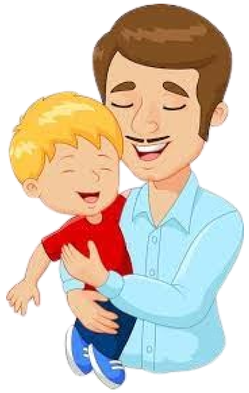

Here is the picture of Ragu and his dad.

Let's see who got the biggest hand.

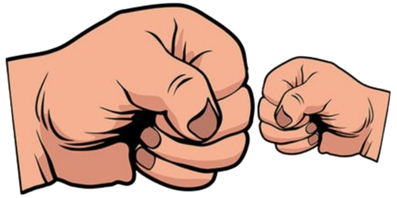

This is Ragu's dad hand

This is Ragu's hand.

From the above, we can say that

Ragu's dad hand is bigger than Ragu's hand.

Ragu's hand is smaller than Ragu's dad hand.

Here is the 2 different trees, Let us find which is the largest one.

Tree 1 Tree 2

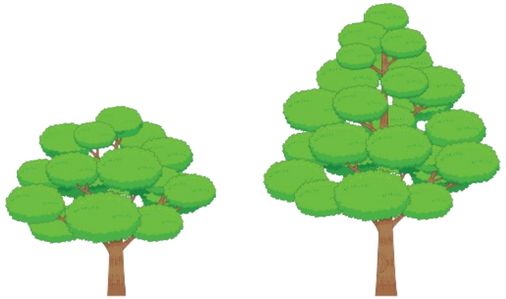

Tree 2 is the biggest one when compared to Tree 1.

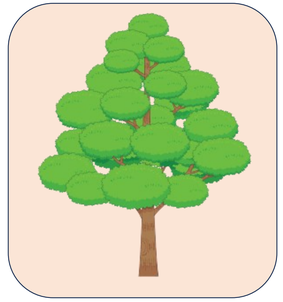

Tree 2 is taller than Tree 1.

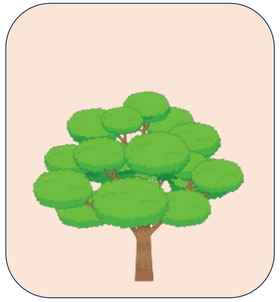

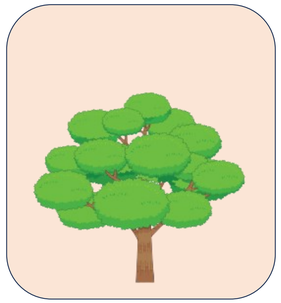

Tree1 is smaller than Tree 2.

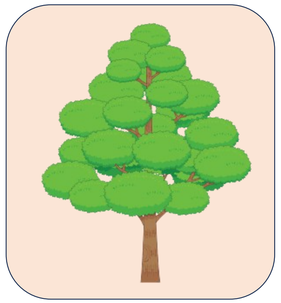

Here is the 2 different plants, Let us find which has less leaves.

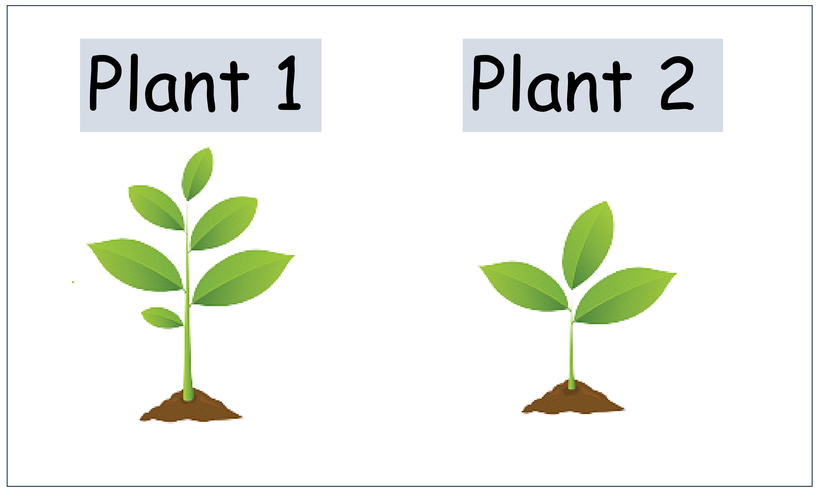

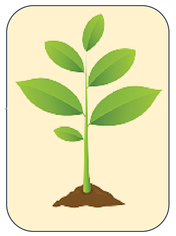

Plant 1 has 6 leaves.

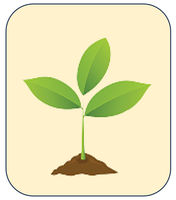

Plant 2 has 3 leaves.

6 leaves means 6 ones.

3 leaves means 3 ones.

6 is greater than 3

3 is less than 6

Plant 1 has more leaves than plant 2.

Plant 2 has less leaves than plant 1.

Find which nest has less eggs.

Nest 1

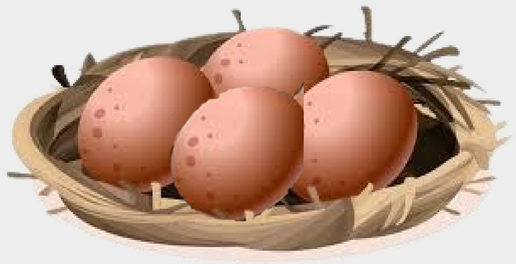

It has 4 eggs.

Nest 2

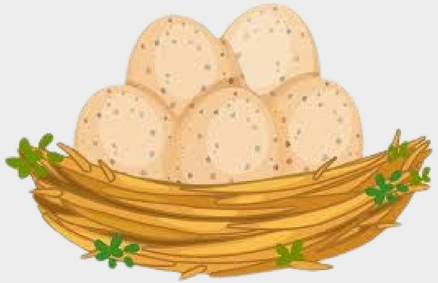

It has 5 eggs.

4 Eggs means 4 ones.

5 Eggs means 5 ones.

4 is less than 5

5 is greater than 4

Nest 1 has **less eggs** than nest 2.

Nest 2 has **more eggs** than nest 1.

Ram and Renu are brother and sister. They went to garden and picked fruits. Let's see who picked more fruits?

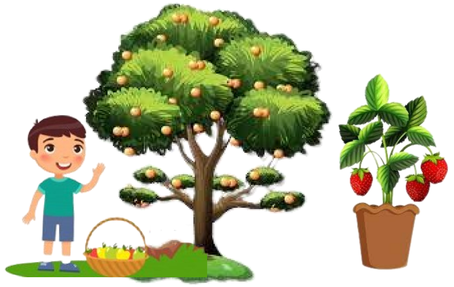

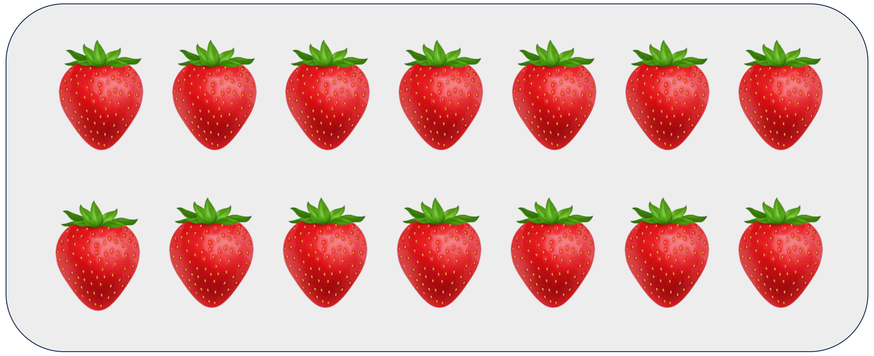

Ram

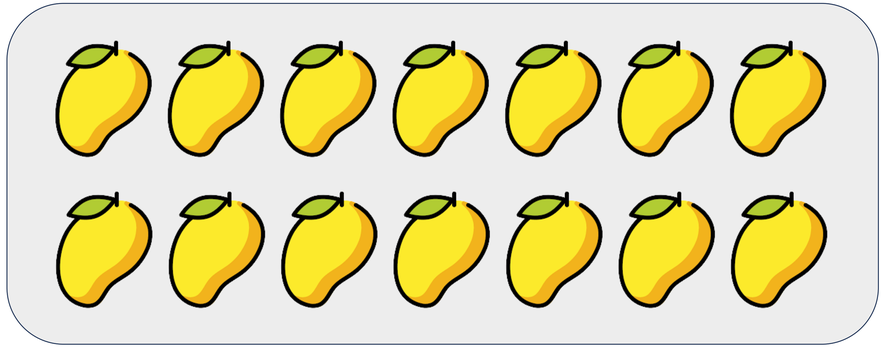

Renu

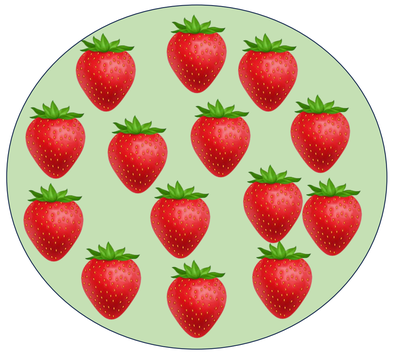

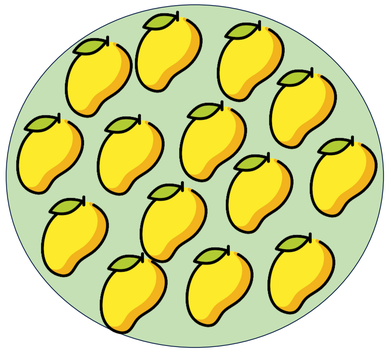

Ram picked 14 strawberries.

Renu picked 14 mangoes.

14 fruits ---> 14 ones.

14 equals to 14

Both Ram and Renu picked 14 fruits.
They picked equal number of fruits.

Let us find who got more balloons.

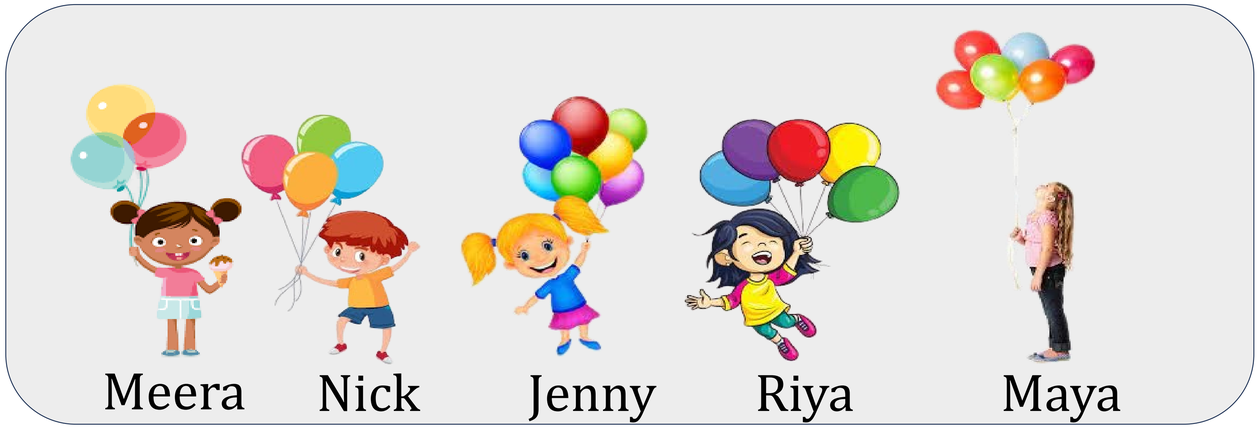

- Meera 3 balloons
- Nick 4 balloons
- Jenny 7 balloons
- Riya 5 balloons
- Maya 6 balloons

- Meera has less balloons than maya.
- Nick has more balloons than Meera.
- Jenny has more balloons than Riya.
- Riya has less balloons than Jenny.
- Maya has more balloons than nick.

This is the list of math marks. Let us compare the marks.

Name	Math marks
Arjun	90
Nila	96
Leela	95
Aakash	100
Lidiya	90

- Arjun(90) has less marks than Nila(96).
- Leela(95) has less marks than Aakash(100).
- Aakash(100) has more marks than Lidiya(90).
- Nila has(96) more marks than Arjun(90).
- Lidiya(90) has less marks than Leela(95).
- Aakash(100) has more marks than Nila(96).
- Arjun(90) has equal marks to Lidiya(90).
- Nila(96) has less marks than Aakash(100).

www.kooracademy.com