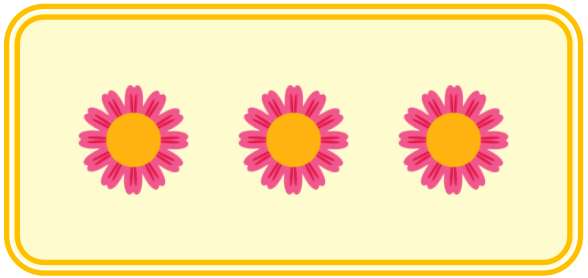

MORE AND Fewer

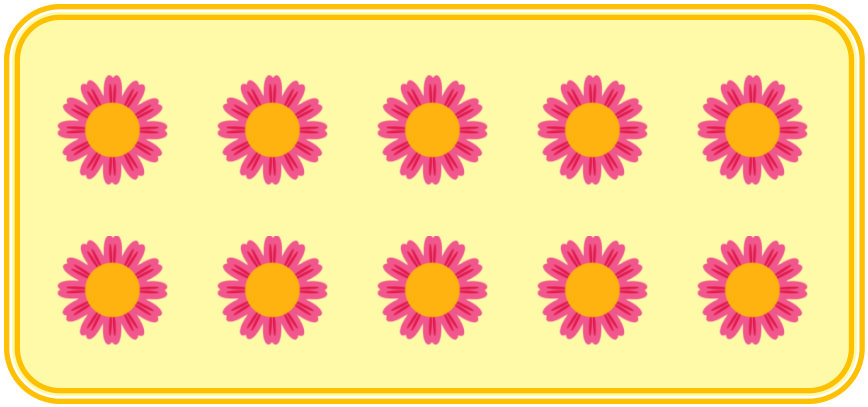

Which box contains fewer dogs?

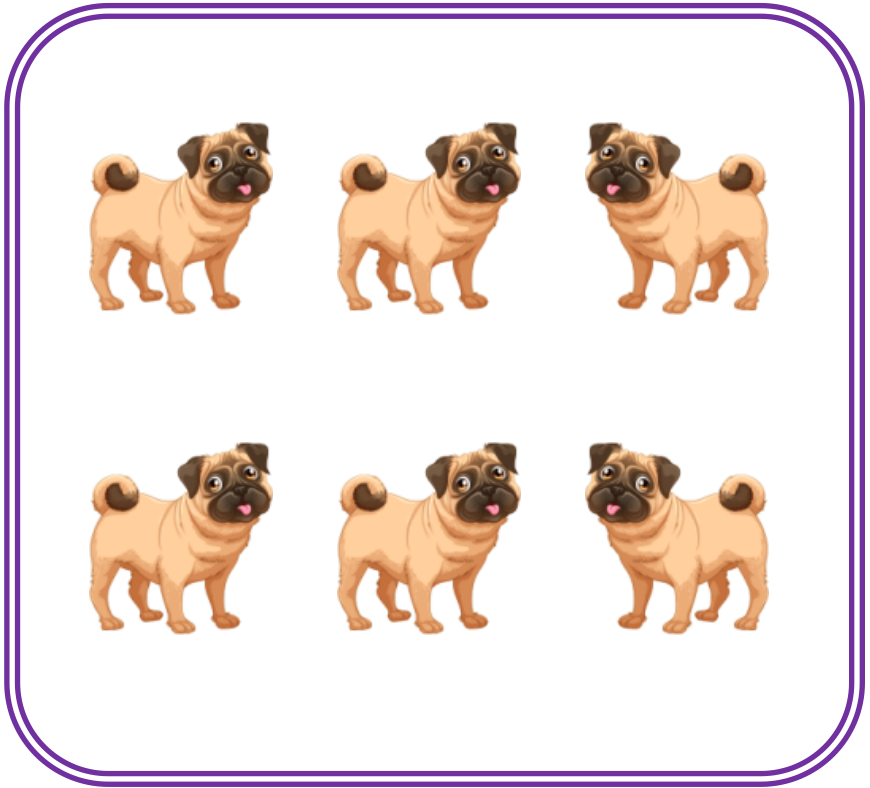

A

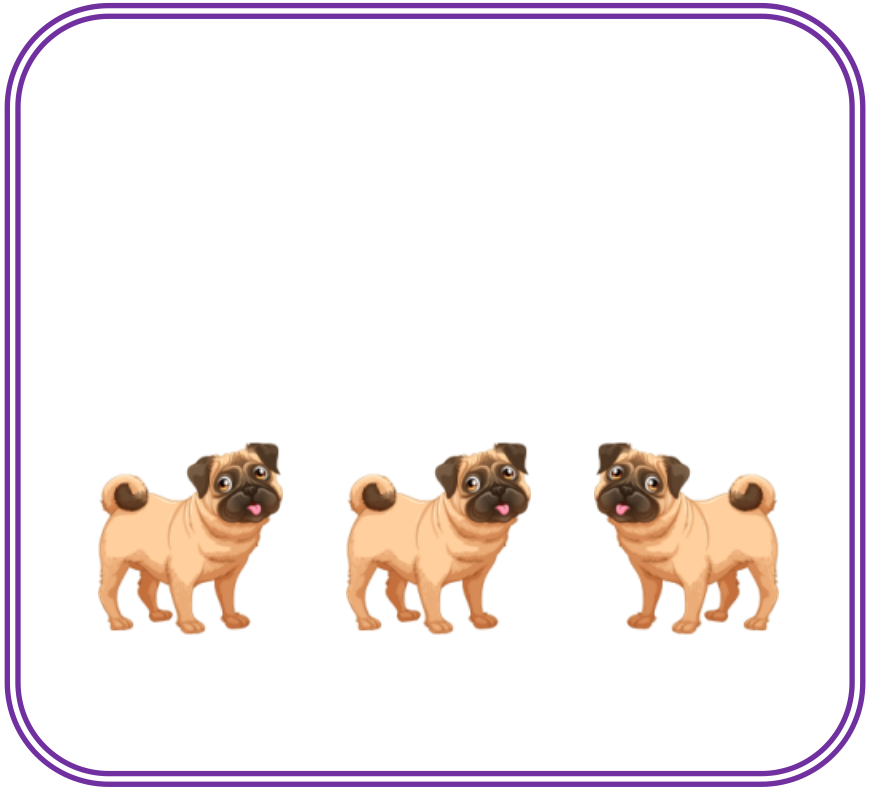

B

Which box contains More Apples?

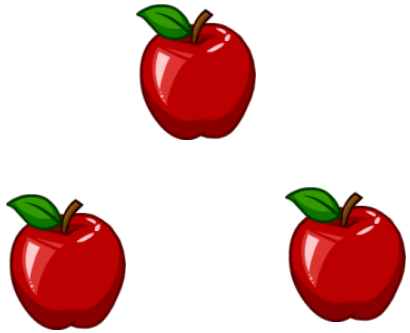

A

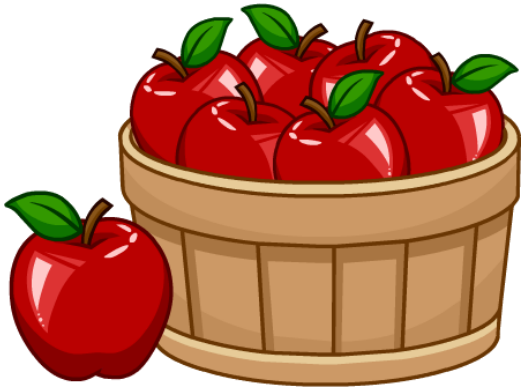

B

Which box contains More Biscuits?

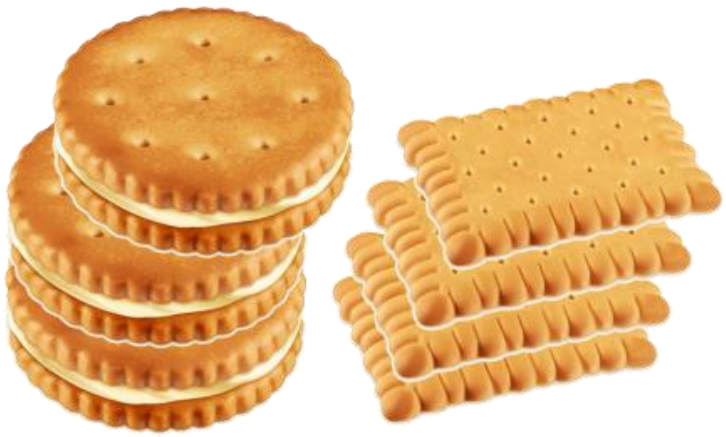

A

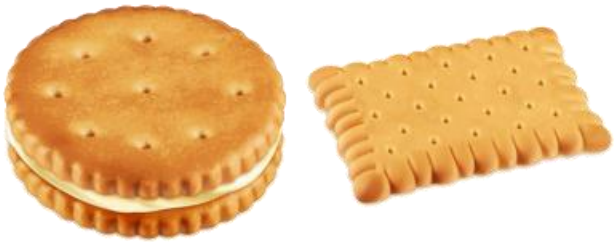

B

Which box contains Fewer Children's?

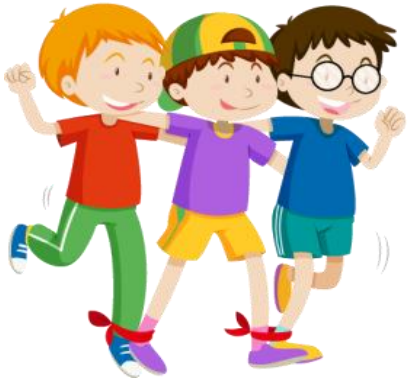

A

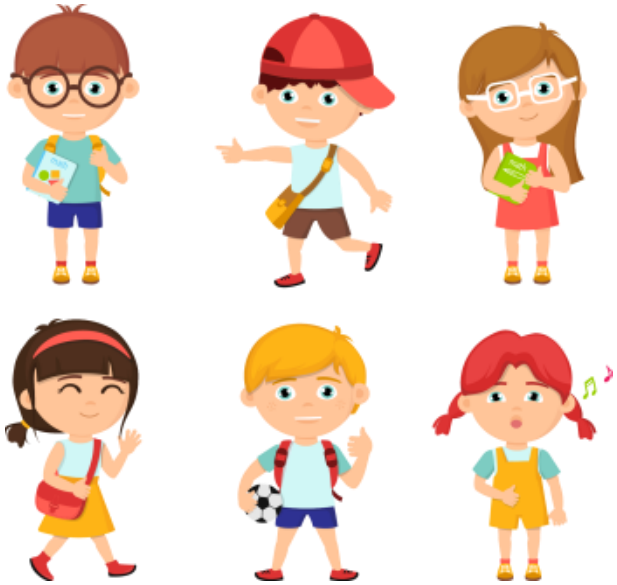

B

Which box contains Fewer Flowers?

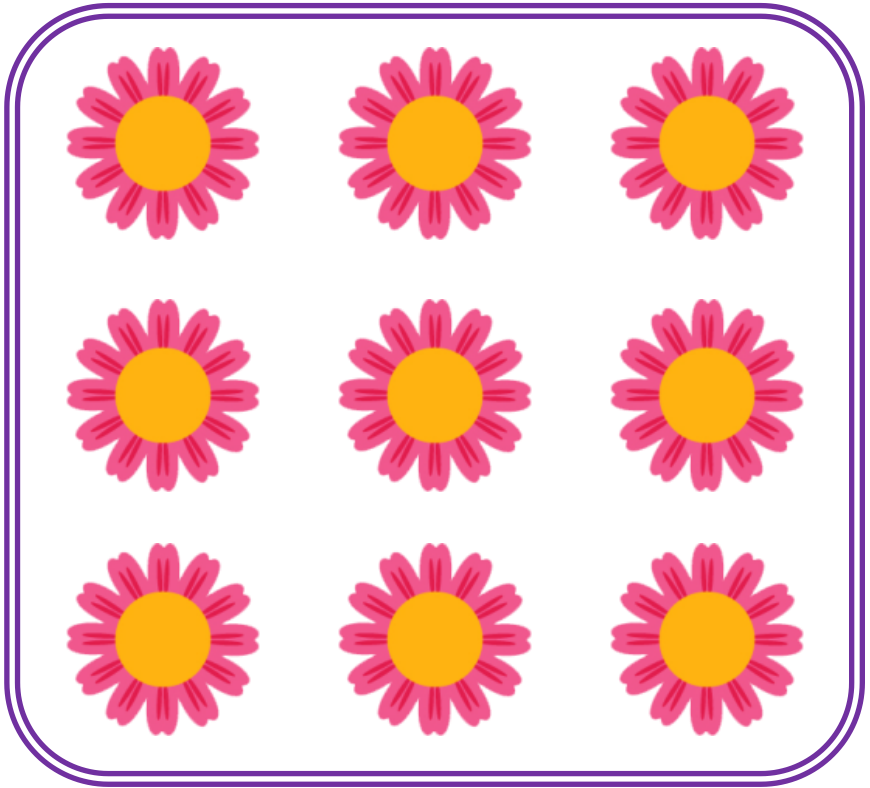

A

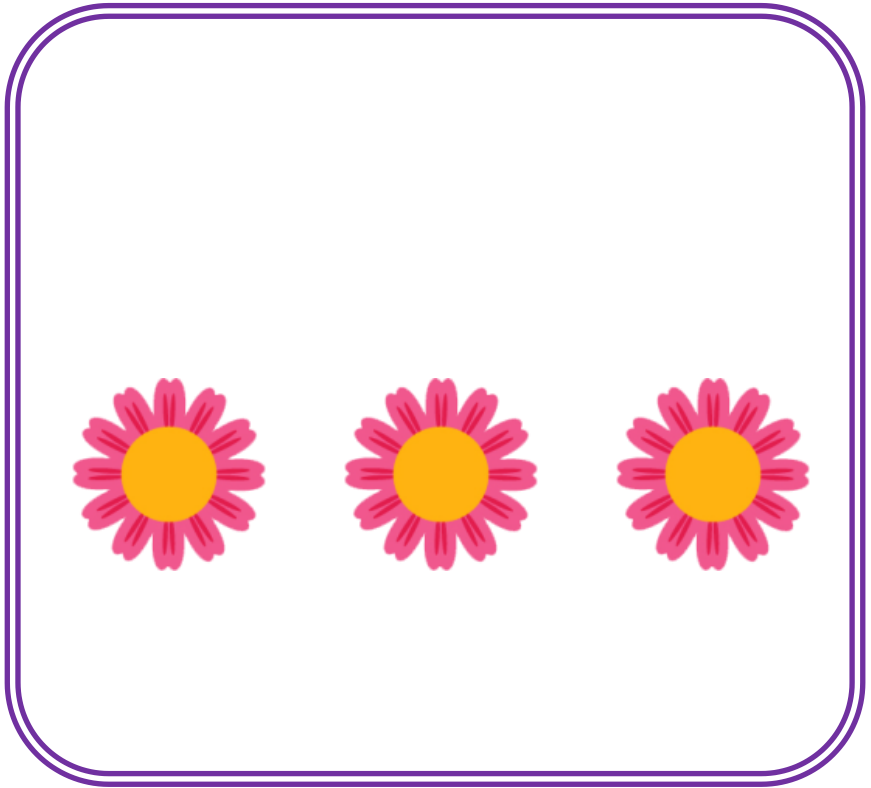

B