AM and PM

How many hours in a day?

24 hours divided into _____ parts.

Each part has _____ hours.

Those parts are called _____ , _____

AM -

PM -

Which part of the day can be called as A.M?

Which part of the day can be called as P.M?

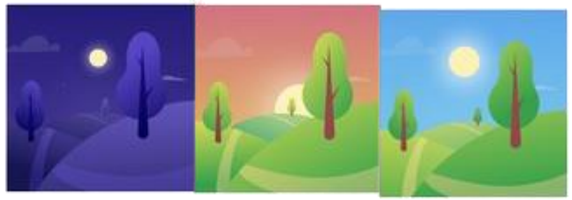

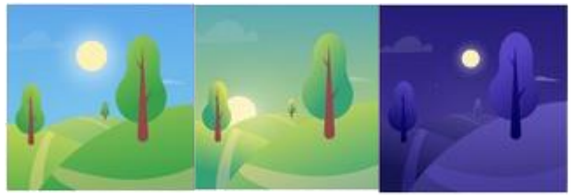

Which picture represent A.M and which one is P.M?

Latha doing her homework at 5:00 after comeback from school.

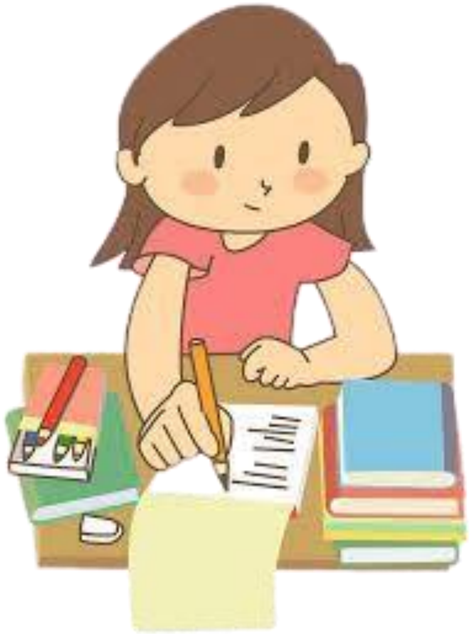

Did Latha doing her homework at 5:00 A.M. or 5:00 P.M.?

This family having dinner at 8:00

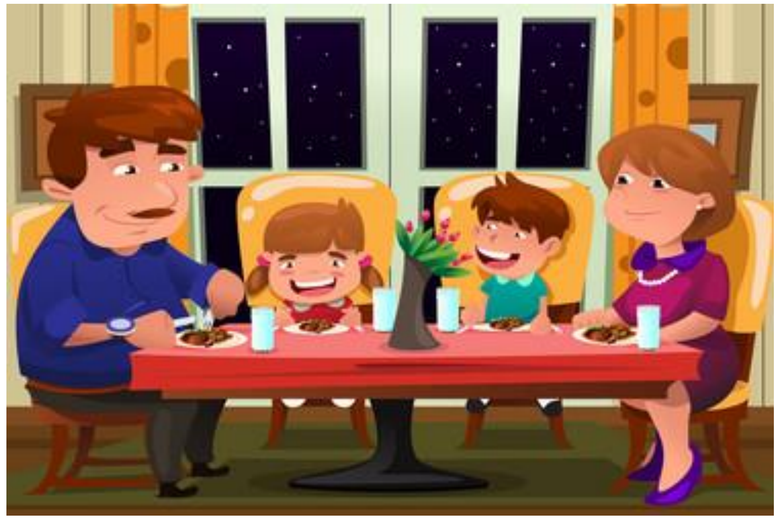

Did they having dinner at 8:00 A.M. or 8:00 P.M.?

Brushing teeth at 6:30 before having breakfast.

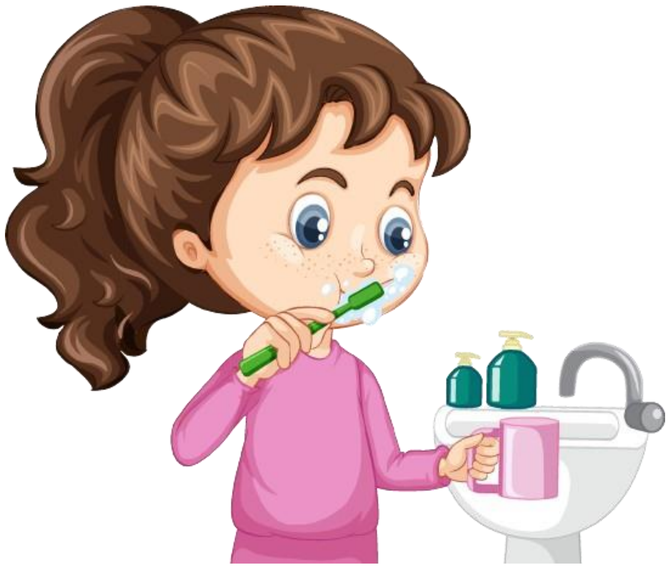

Brushing teeth at 6:30 A.M. or 6:30 P.M.