Word problem for weight using subtraction - Metric units

- Zoe and Liam are making a salad. Zoe cuts 90 grams of lettuce and Liam cuts 40 grams of lettuce. How much more lettuce does Zoe cut than Liam?

- Ram has a collection of coins that weighs 300 grams. He gives 75 grams of coins to his sister. How much does his collection weigh now?

www.kooracademy.com

- A baker starts with 6 kilograms of flour and uses 3 kilograms for a cake. How many kilograms of flour are left?

- A child weighs 26 kilograms before dinner and loses 1 kilograms while playing afterward. What is their weight after playing in kilograms?

www.kooracademy.com

- Pavi has a bag of flour that weighs 4.2 kilograms. She uses 1.5 kilograms of flour to make a cake. How much flour does she have left in the bag?

- A child weight 25 kilograms and 700 grams before lunch. After eating, the child weight 26 kilograms and 200 grams. How much weight did the child gain in grams?

www.kooracademy.com