# ODD AND EVEN NUMBERS

# Let us find odd and even numbers

Question 1 :

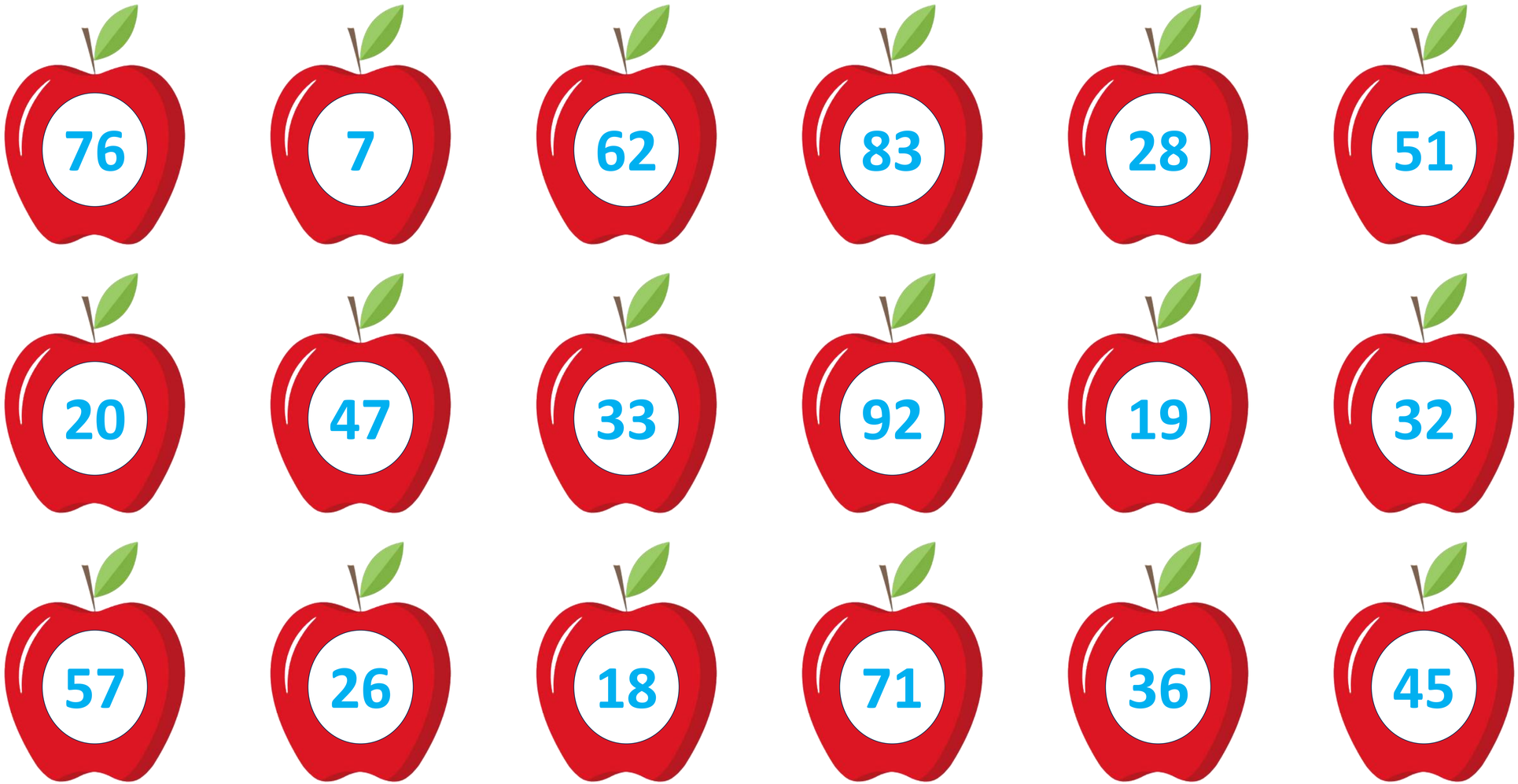

# Find which one is odd numbers which one is even numbers

## Question 2 :

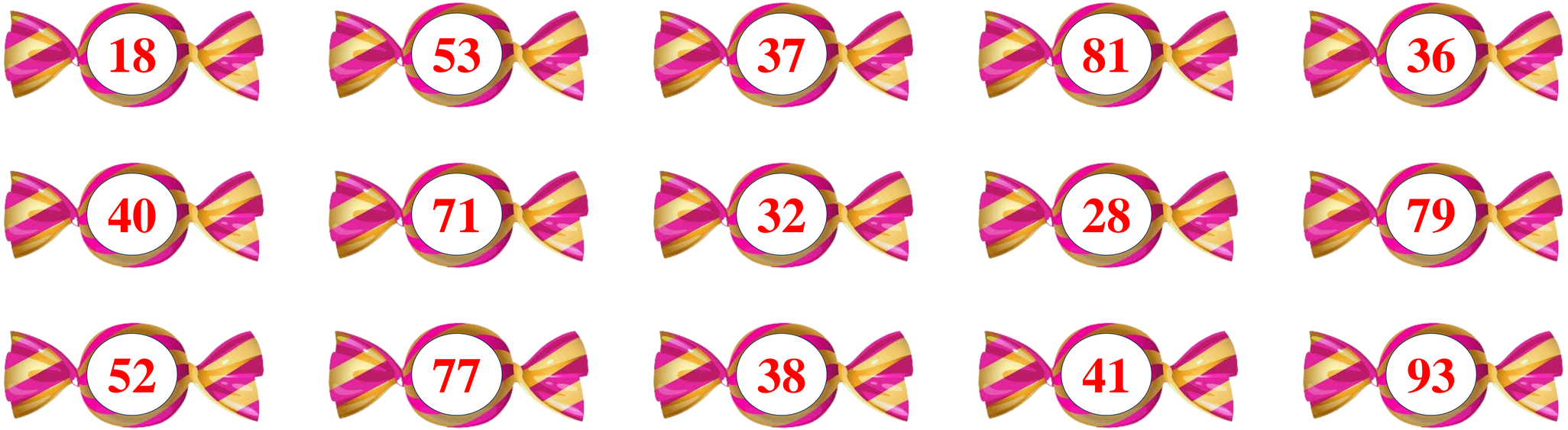


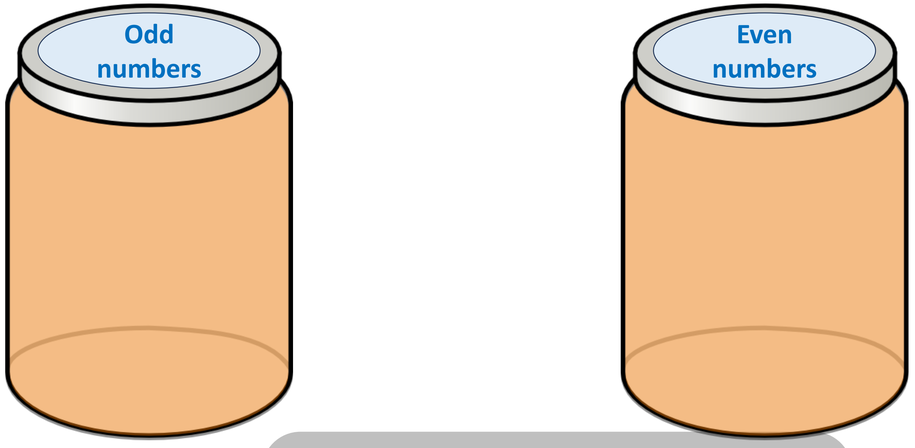




www.kooracademy.com

## Question 3 :

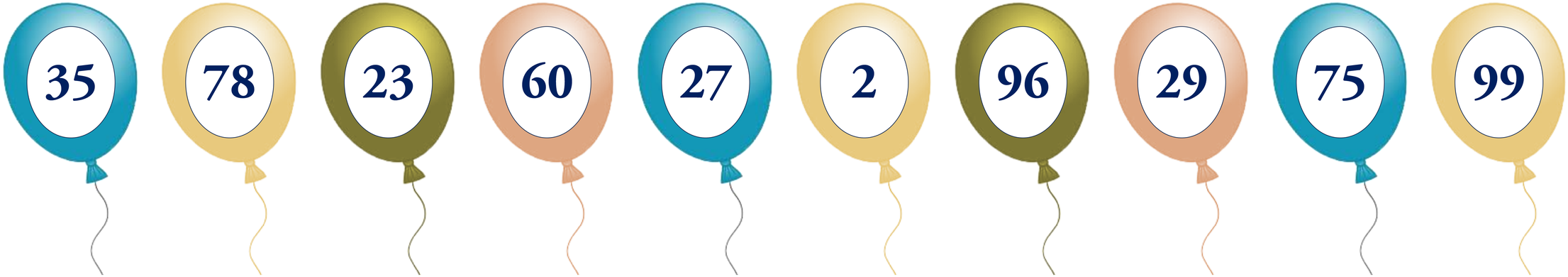

Separate odd and even numbers

## Question 4 :

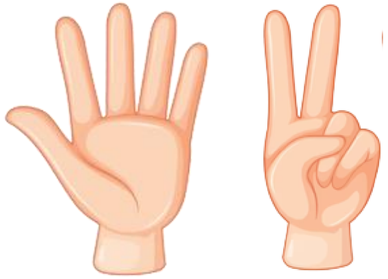

Is 7 an even number or an odd number ?

# Count and say whether it is even or odd

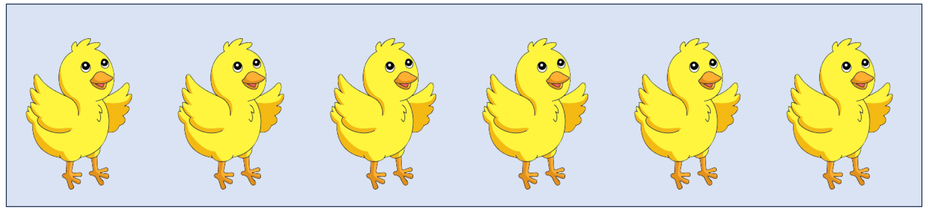

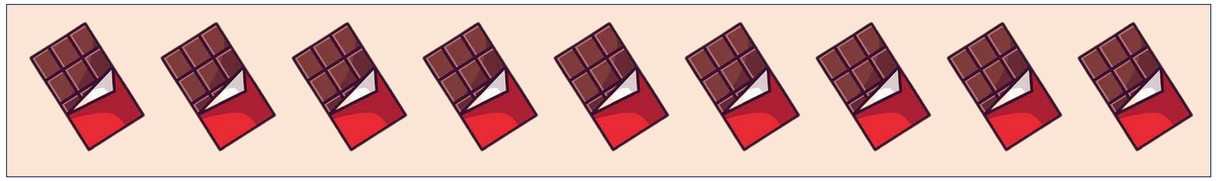

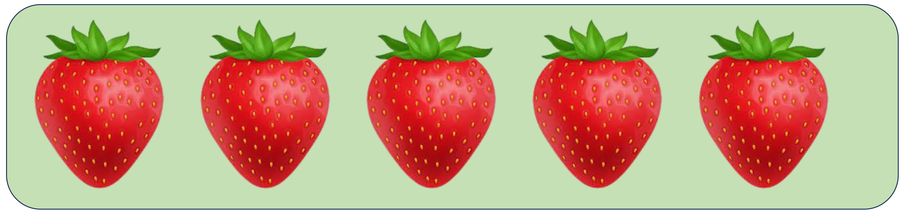

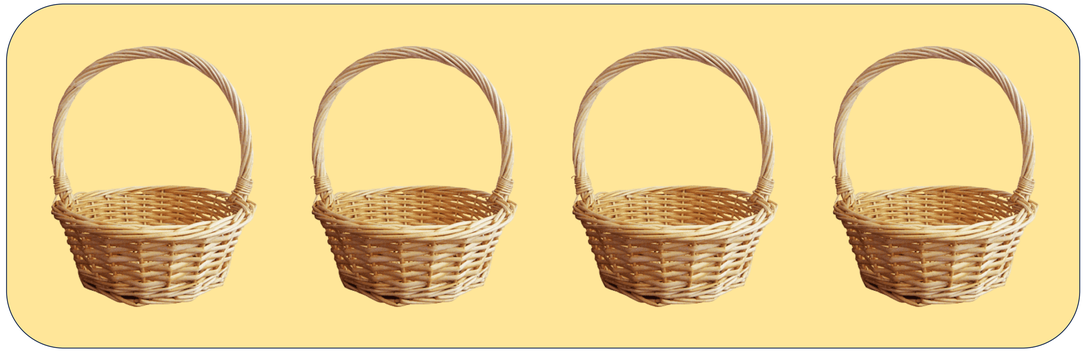

# Say whether the statement is true or false

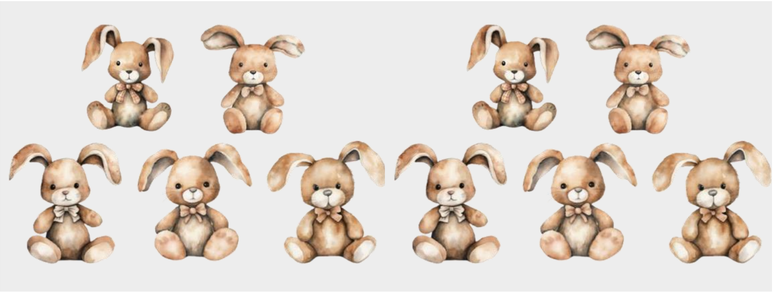

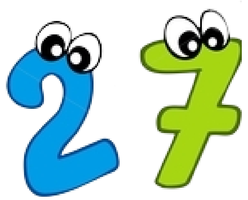

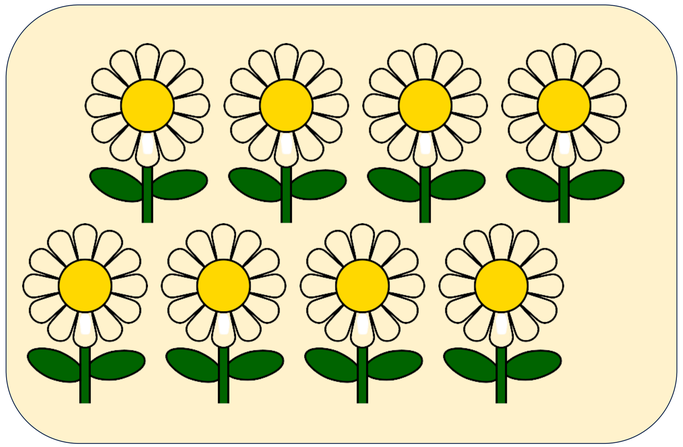

10 is an even number

27 is an even number

8 is an odd number

# Choose the correct answer (Odd or Even)

| | | |
|---|---|---|
| 12 | 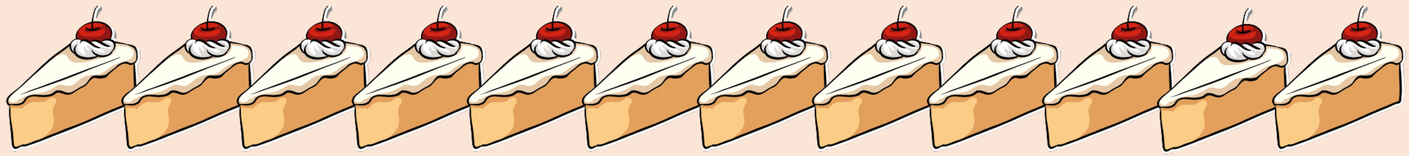 | Odd or Even? |
| 9 | 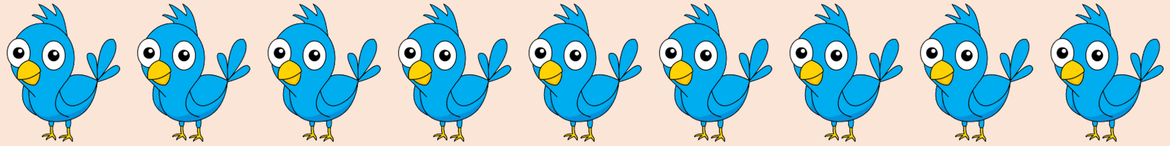 | Odd or Even? |
| 11 | 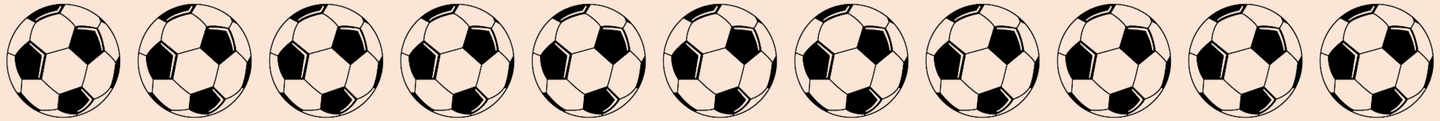 | Odd or Even? |
| 6 | 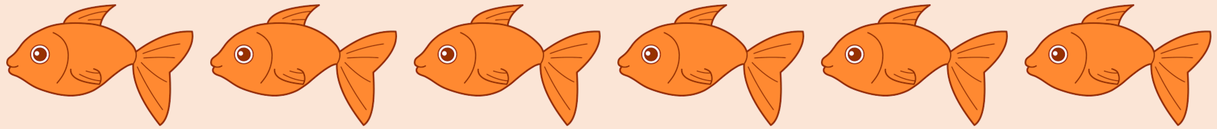 | Odd or Even? |
| 13 | 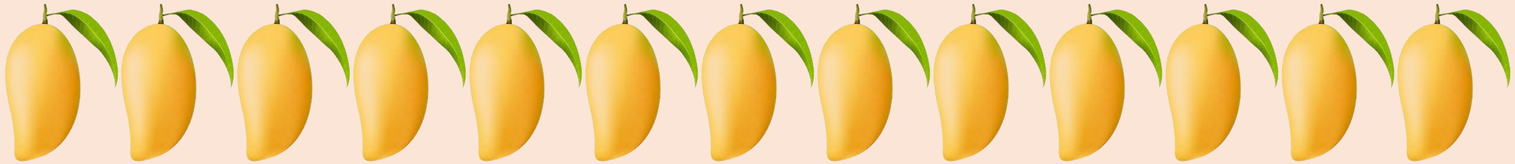 | Odd or Even? |



www.kooracademy.com