Add one or two more objects

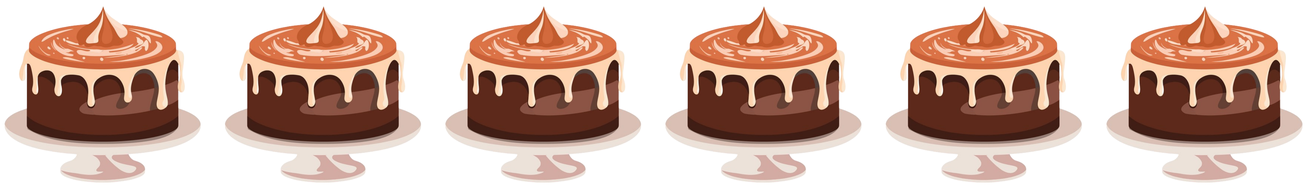

What will be the count after adding 1 more cake to 6 cakes?

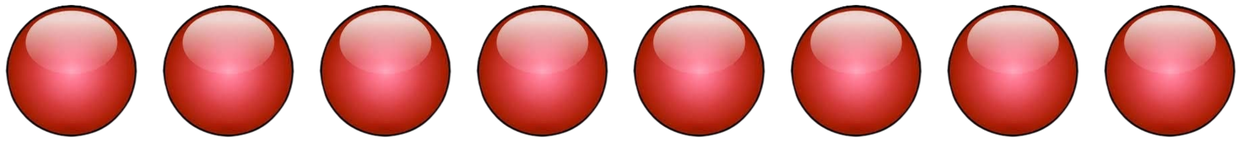

What will be the count after adding 2 more marbles to 8 marbles?

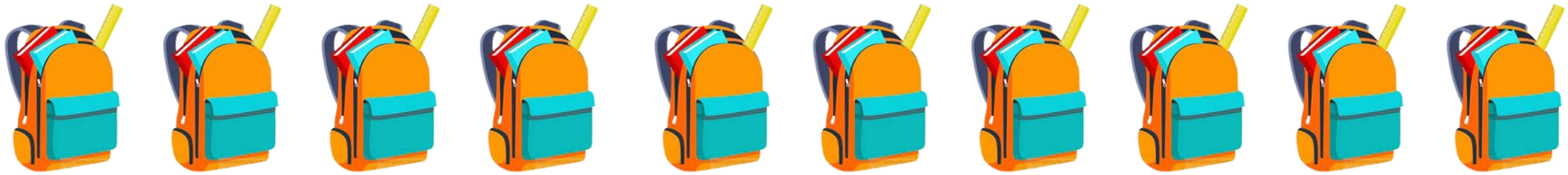

What will be the count after adding 1 more bag to 10 bags?

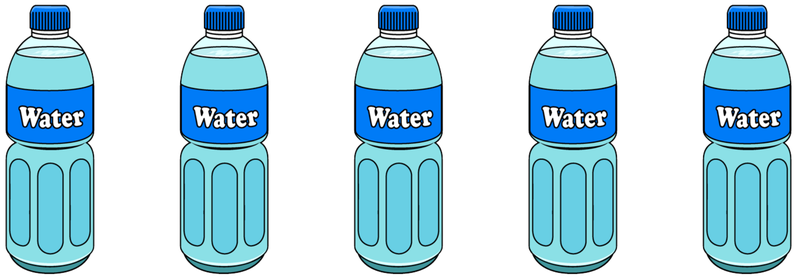

What will be the count after adding 2 more water bottles to 5 water bottles?

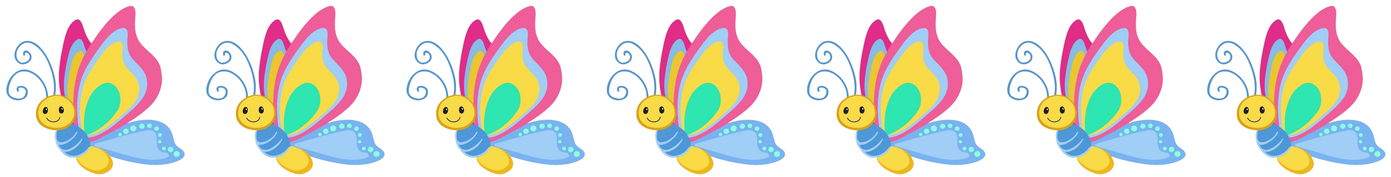

What will be the count after adding 2 more butterflies to 7 butterflies?

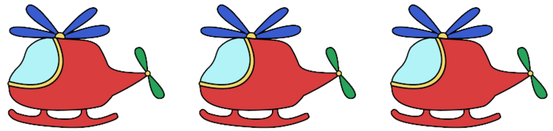

What will be the count after adding 1 more helicopter to 3 helicopter?