Subtraction with Europe Money

Subtract the given coins

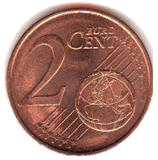

- 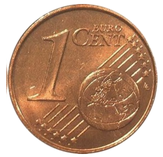

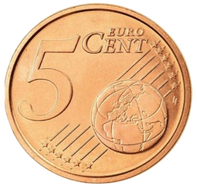

=

- 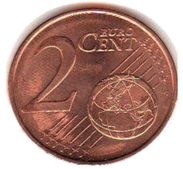

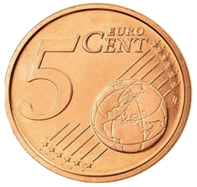

=

- 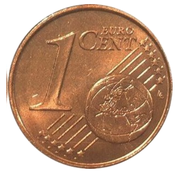

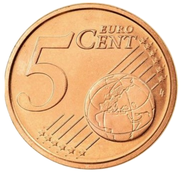

=

- 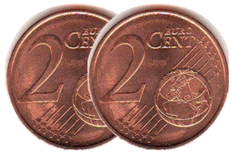

=

Subtract the given coins

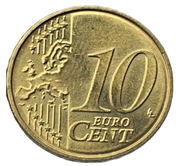

-

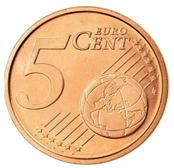

=

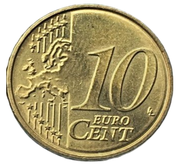

-

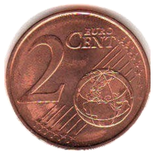

=

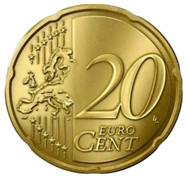

-

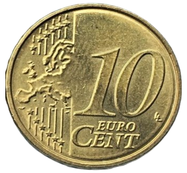

=

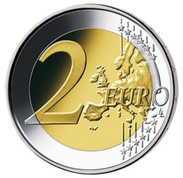

-

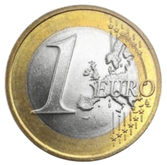

=

Subtract the given coins

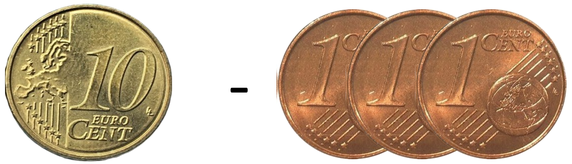

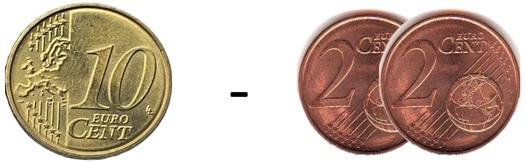

-

=

-

=

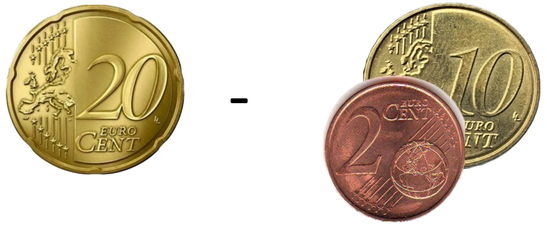

-

=

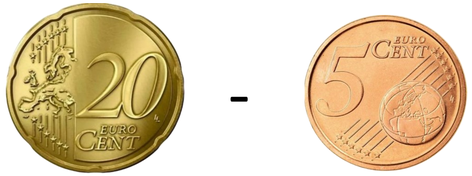

-

=

Subtract the given notes

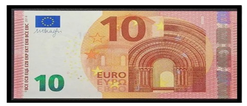

-

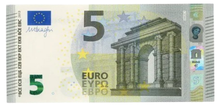

=

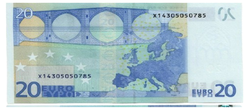

-

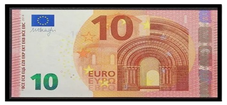

=

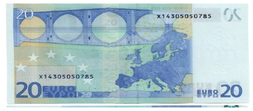

-

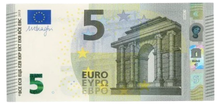

=

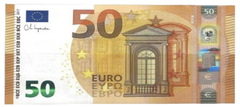

-

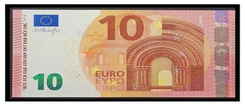

=

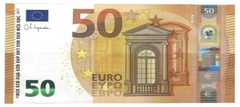

-

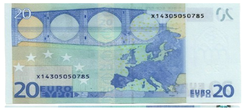

=

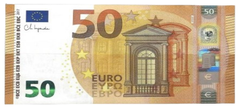

-

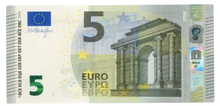

=

Subtract the given notes

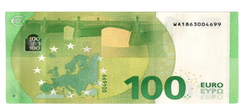

-

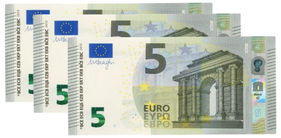

=

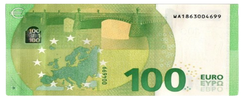

-

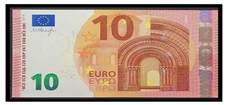

=

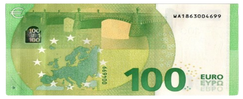

-

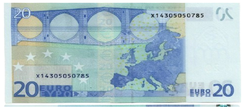

=

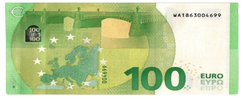

-

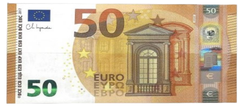

=

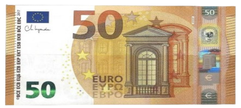

-

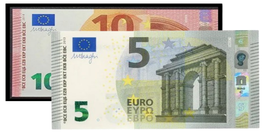

=

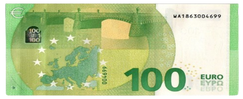

-

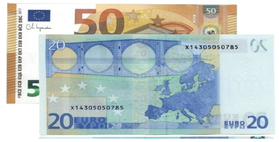

=

Subtract €35 - €12

$$\begin{array}{r} 3\ 5 \\ -\ 1\ 2 \\ \hline \\ \hline \end{array}$$

Subtract 38 - 24 Euro cents

$$\begin{array}{r} 3\ 8 \\ -\ 2\ 4 \\ \hline \\ \hline \end{array}$$

Sanjay has 55 euro cents. He buys a 23 euro cents pencils. How much money does he have left?

$$\begin{array}{r} 5\ 5 \\ -\ 2\ 3 \\ \hline \\ \hline \end{array}$$

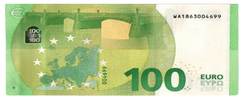

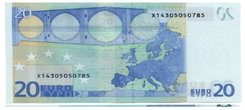

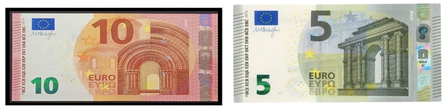

Raj has 100 Euros. He buys 20 euros shirt and 15 euros hoodie. How much money does he have left?

Shirt

Hoodie

€100

€20

€15