ADDITION WITH 10’S

Addition with 10’s

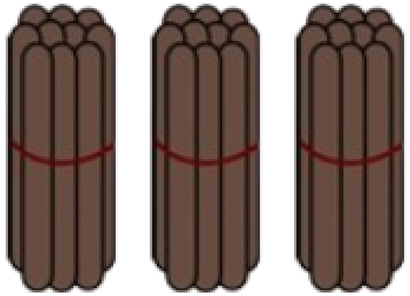

+

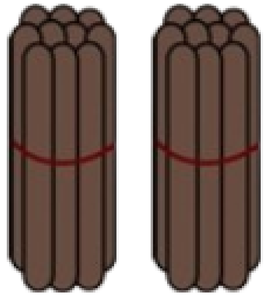

=

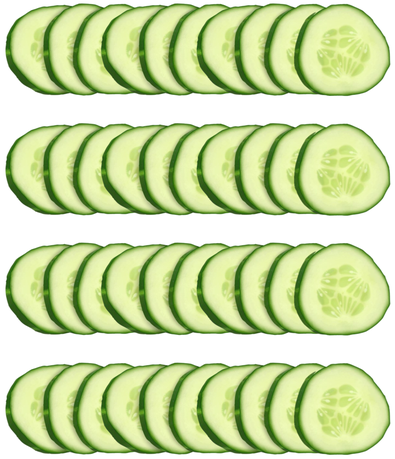

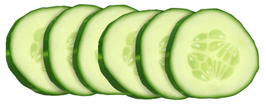

+

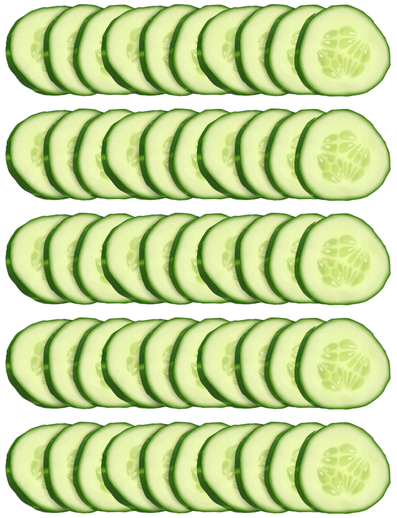

=

Adding 10 to a number

1) Lily planted 14 flowers in her garden, and her mom planted 10 more. How many flowers are in the garden now?

2) Sarah read 18 pages of her book on Monday and 10 pages on Tuesday. How many pages did she read in total?

3) The art teacher has 20 crayons and 10 markers. How many art supplies does she have in total?

Adding a multiple of 10 to another number

$24 + 30 = ?$

$31 + 20 = ?$

$42 + 50 = ?$

$56 + 70 = ?$

$73 + 60 = ?$

$84 + 80 = ?$

Adding a multiple of 10 to another number

$25 + 30 = ?$

$45 + 40 = ?$

$60 + 50 = ?$

$48 + 60 = ?$

$72 + 90 = ?$

$80 + 60 = ?$