COMPARISION OF ONE DIGITS

Compare the numbers of flowers.

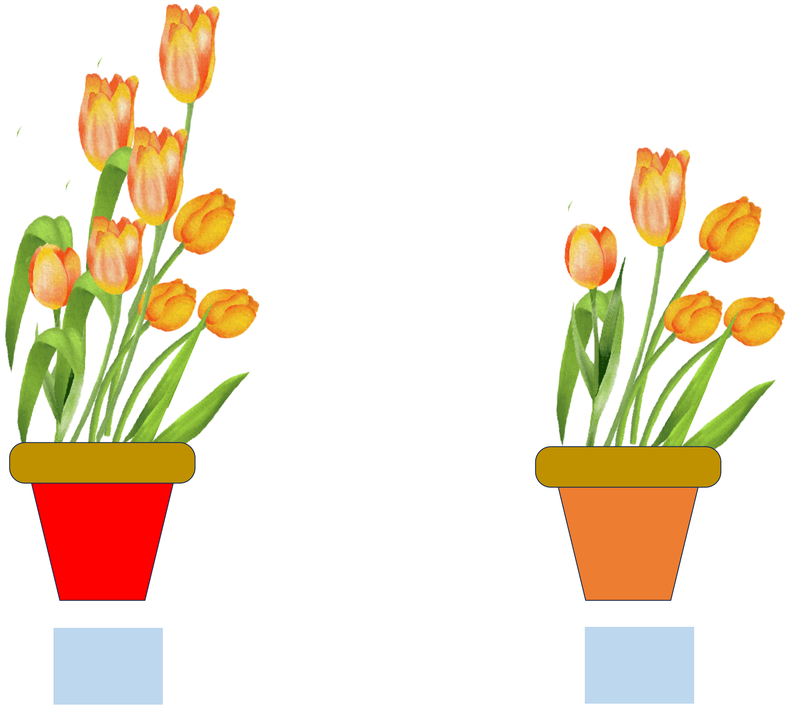

The flowers in the red pot is _____ than the flowers in the orange pot.

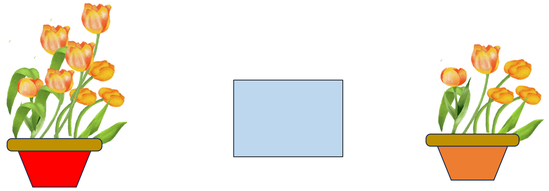

Compare the strawberries in the plant.

Plant 1

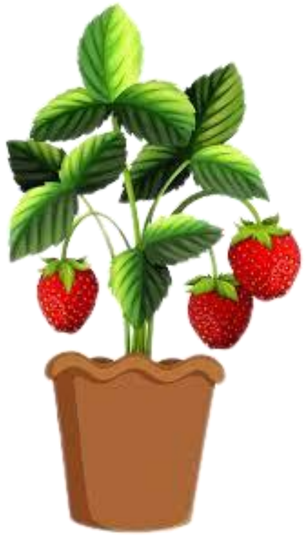

Plant 2

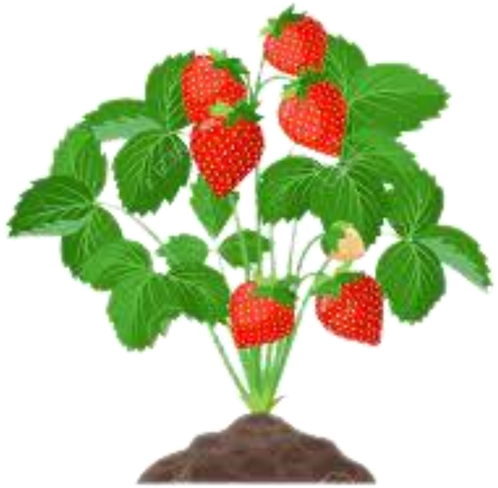

The strawberries in the plant 1 is _____ than the plant 2.

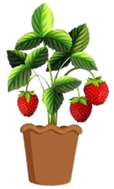

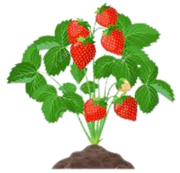

Compare the number of books in the shelf 1 and shelf 2.

Shelf 1

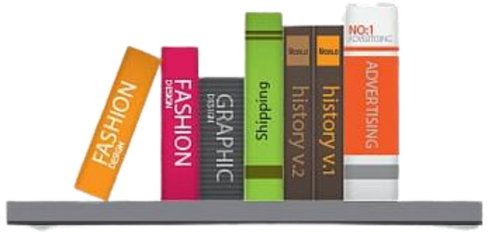

Shelf 2

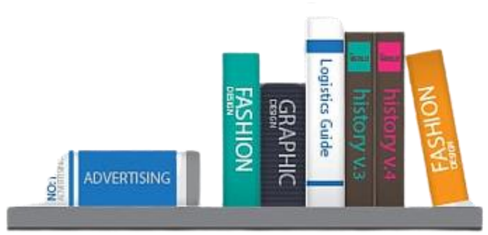

The books in the shelf 1 is _____ the self 2.

Shelf 1 ☐ **Shelf 2**

Compare the number of lady bugs.

Group 1

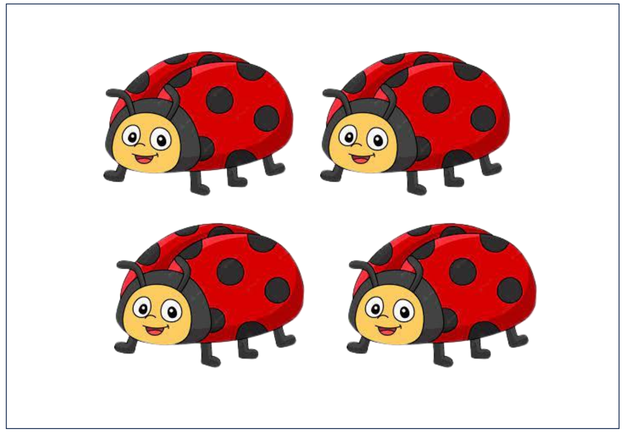

Group 2

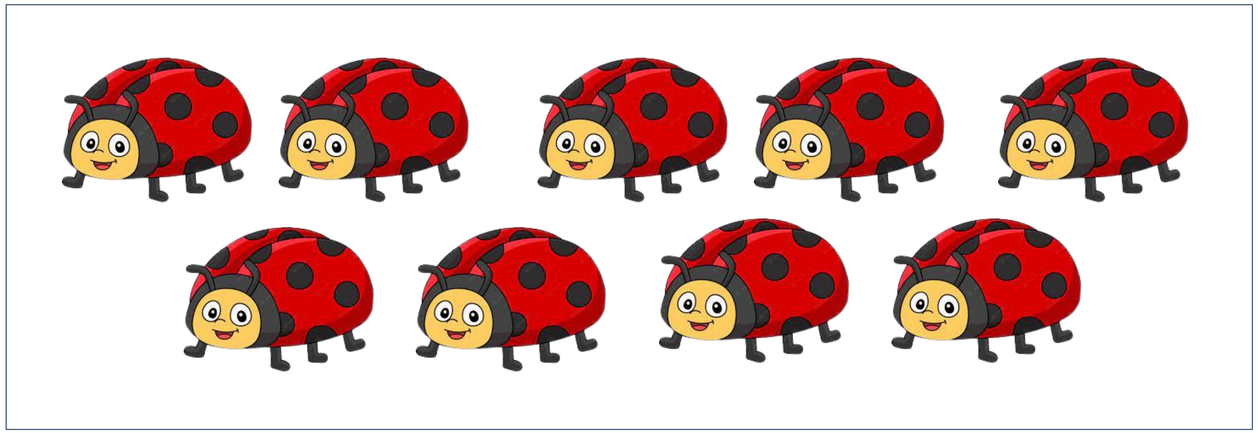

The ladybugs in the group 1 is _____ the group 2.

Group 1 ☐ **group 2**

www.kooracademy.com

Compare the number of fruits in the basket.

Basket 1

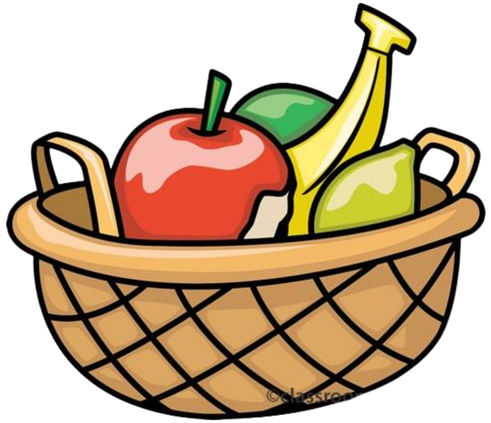

Basket 2

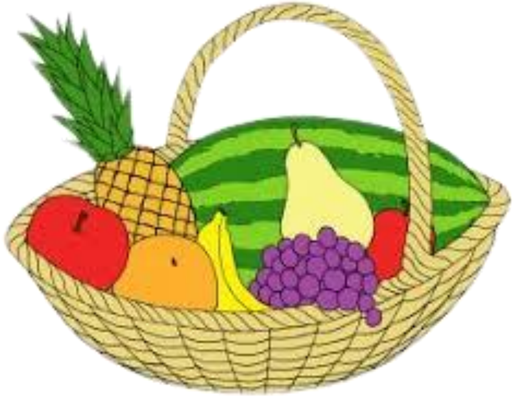

The fruits in the basket 1 is _____ the basket 2.

Basket 1 Basket 2

www.kooracademy.com