COUNT THE NUMBERS FROM 71-80

Count and find How many penguins are there?

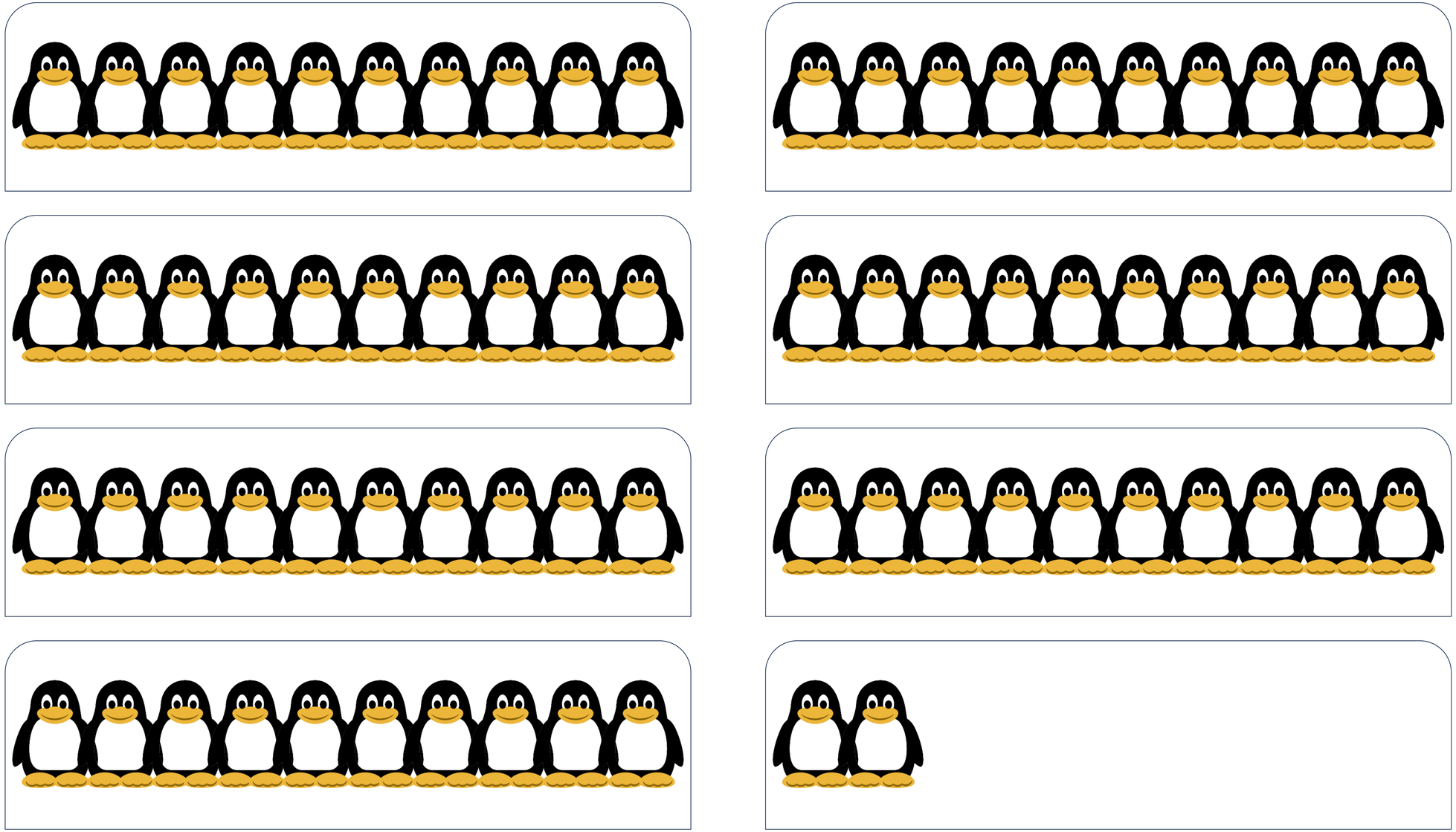

Count and find How many flowers are there?

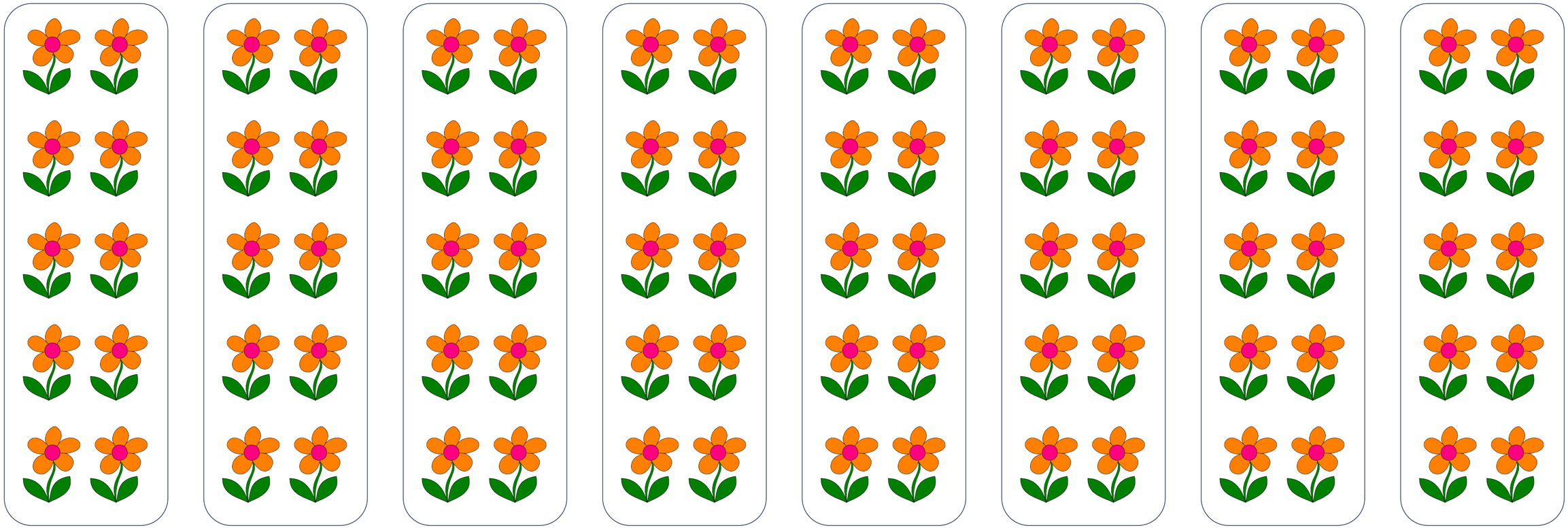

Count and find How many flowers are there?

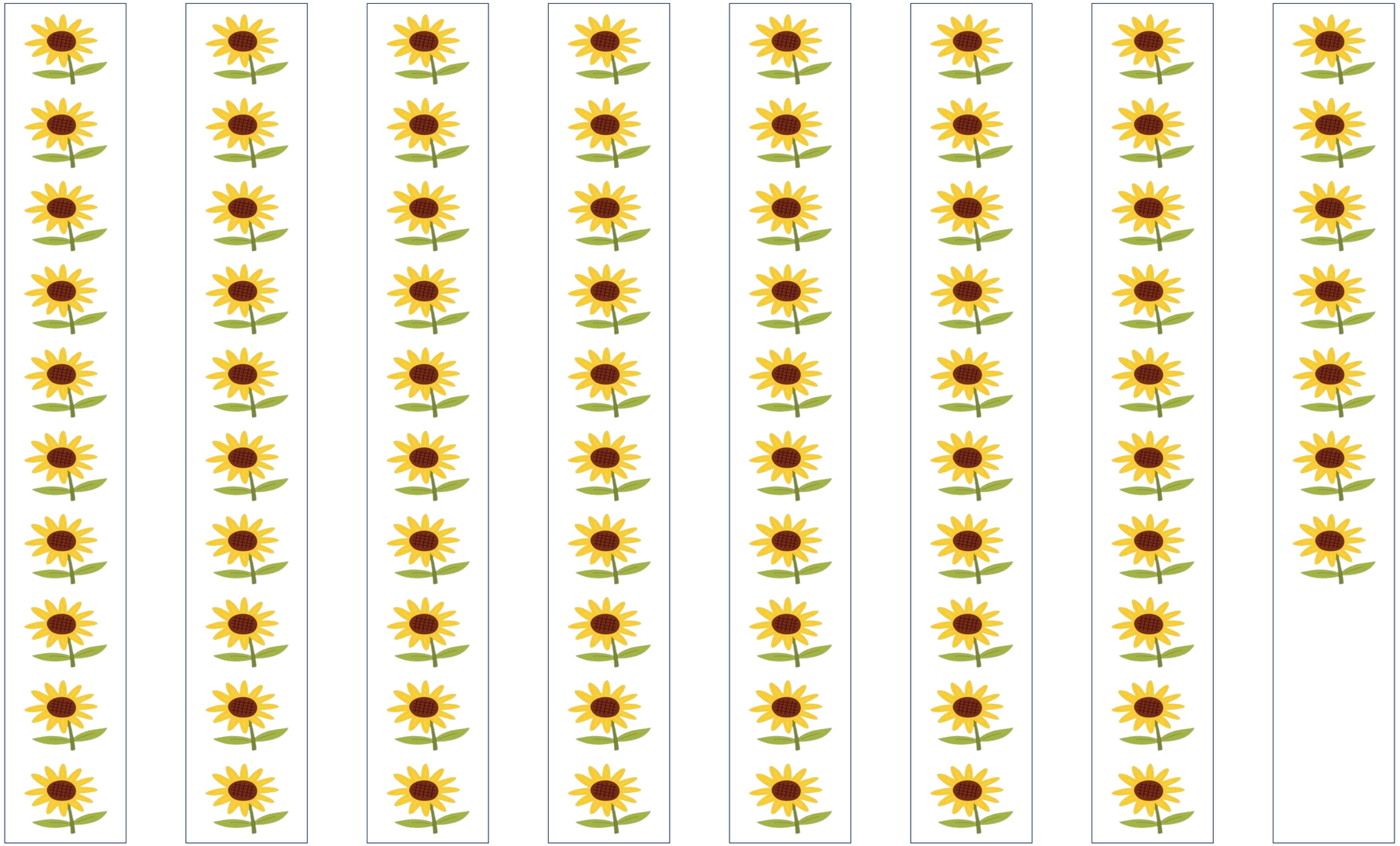

Count and find How many frogs are there?

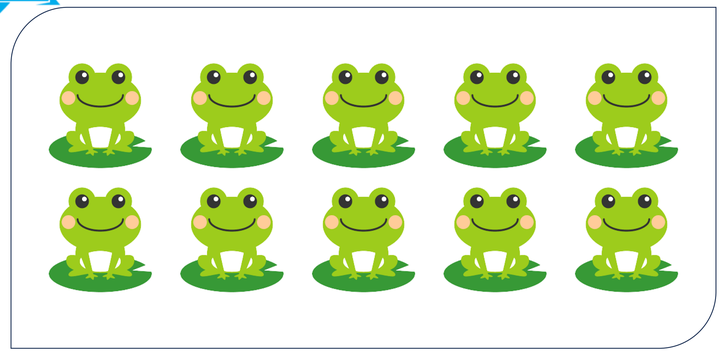

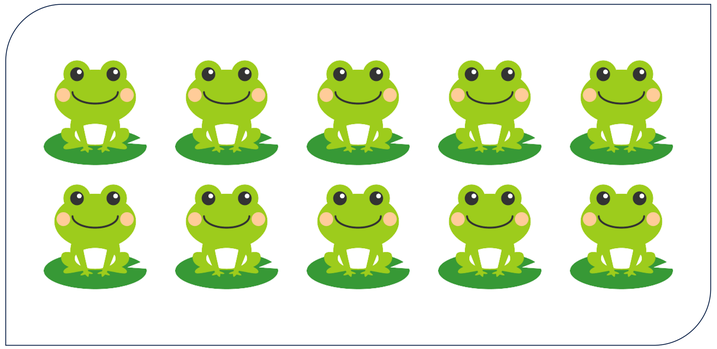

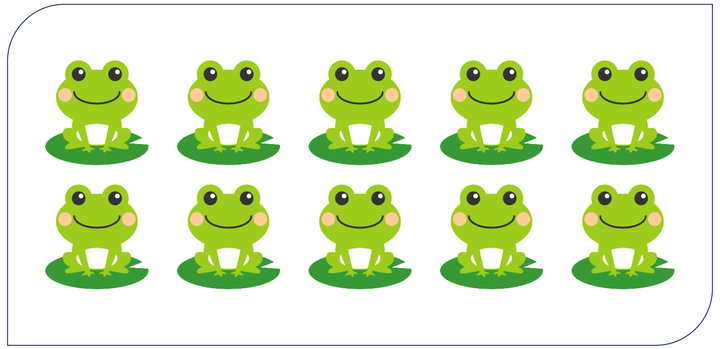

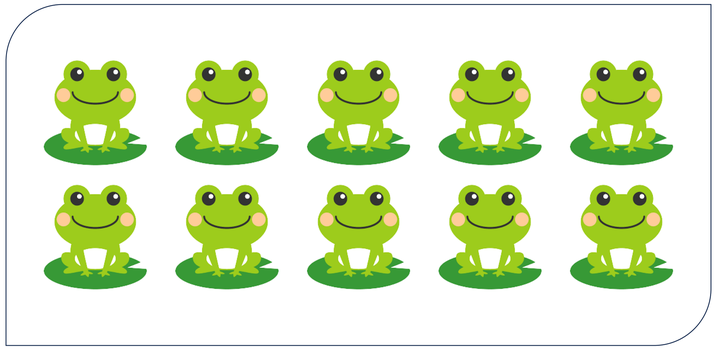

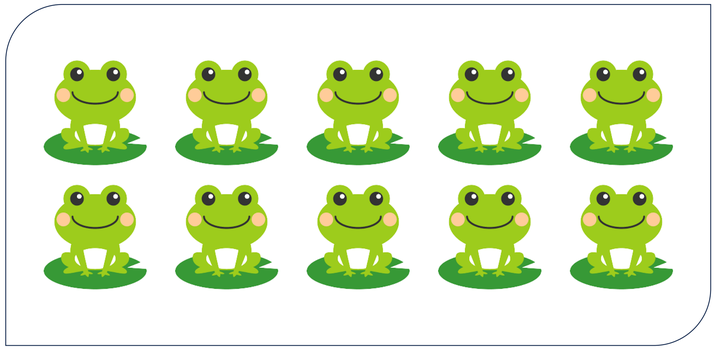

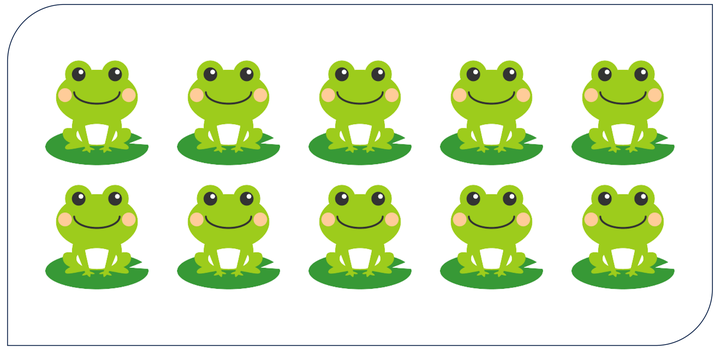

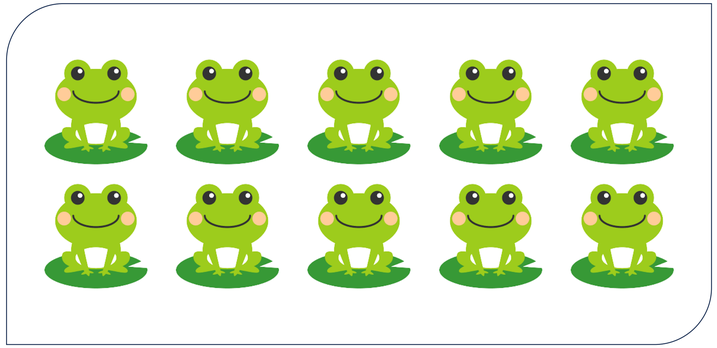

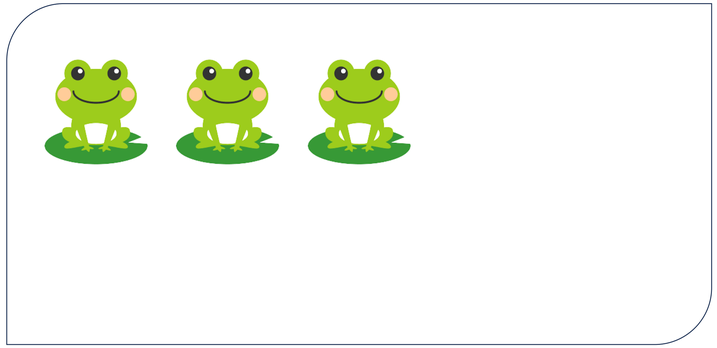

Count and find How many pine apples are there?

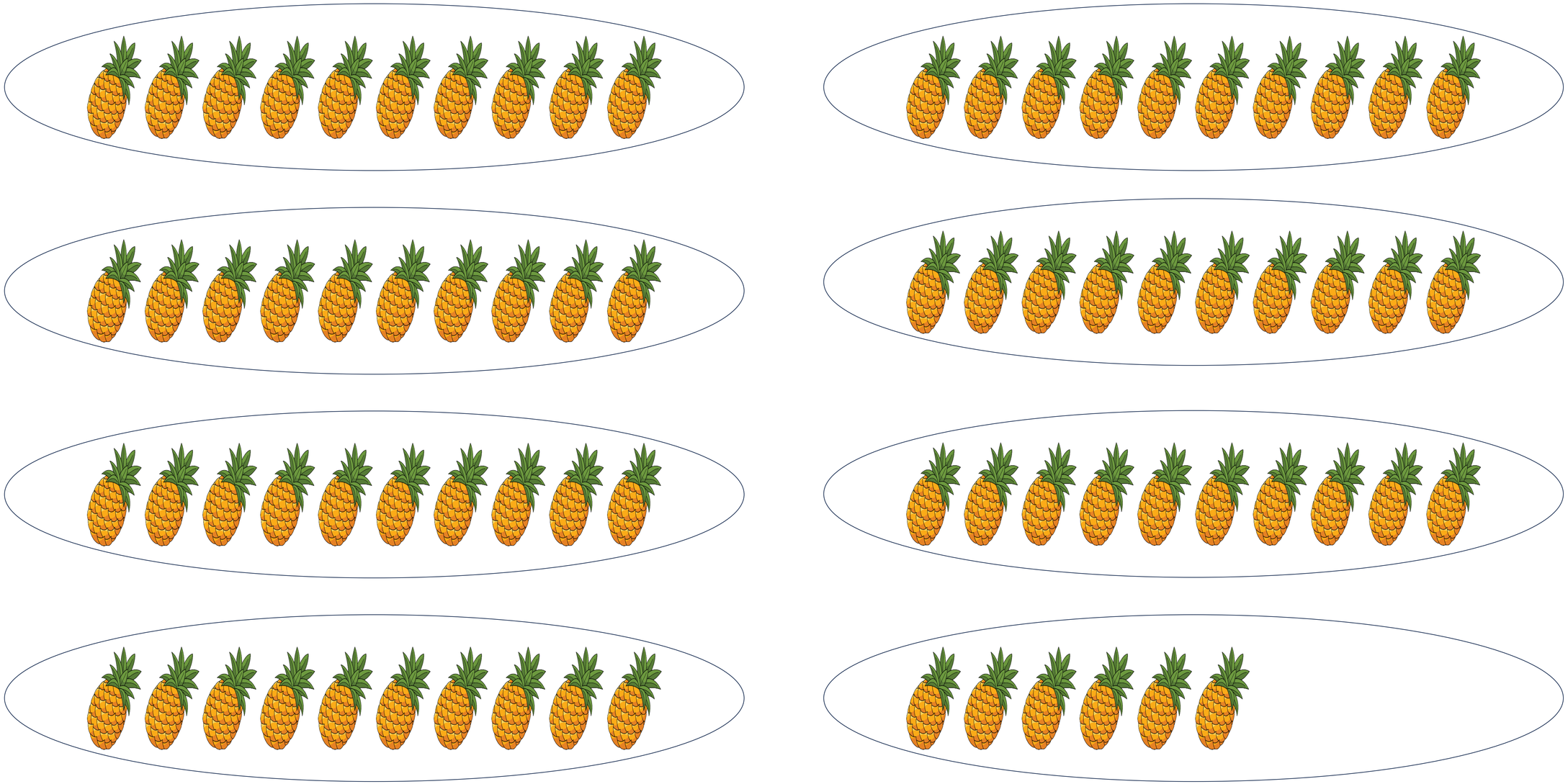