Name: _____ Date: ____ / ____ / _____

Count the objects, write the addends, add and find the answer

i)

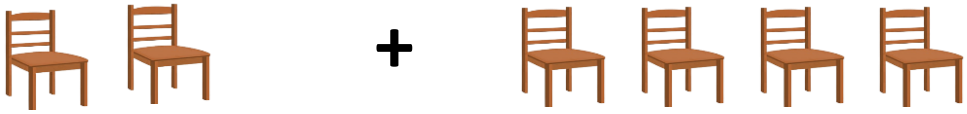

2 + 4 = 6

ii)

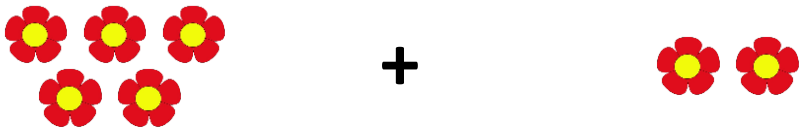

_ + _ = ◯

iii)

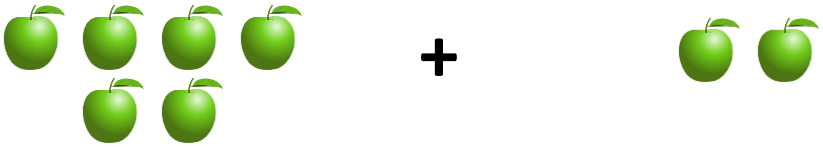

_ + _ = ◯

iv)

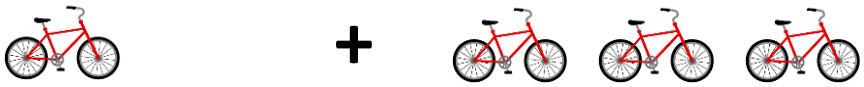

_ + _ = ◯

v)

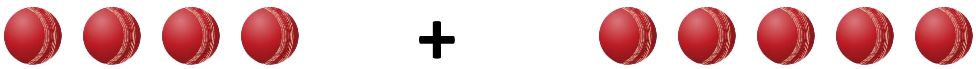

_ + _ = ◯