Name: _____ Date: ____ / ____ / _____

Choose the correct fact for the image, then add and match the correct answer

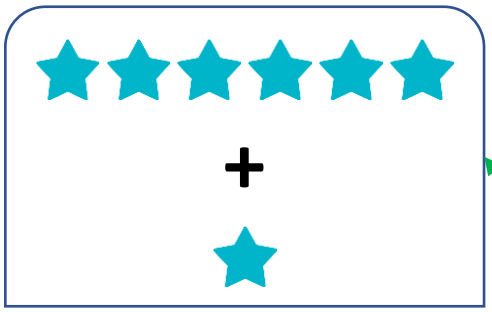

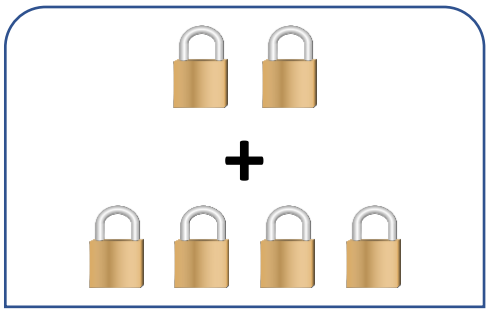

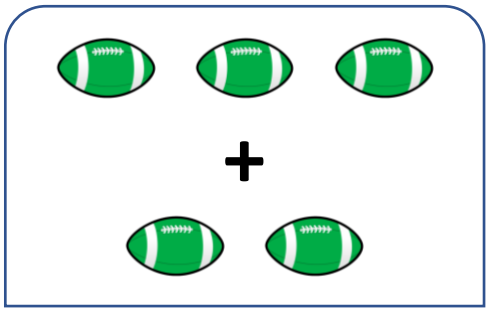

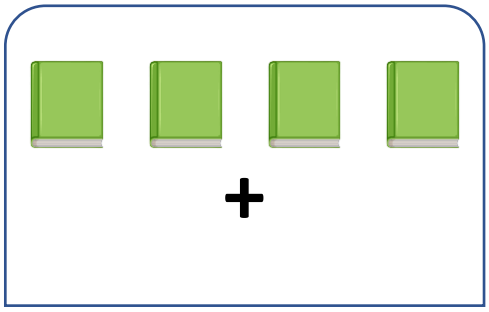

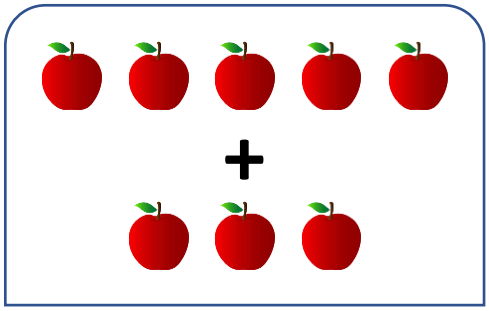

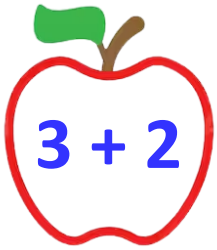

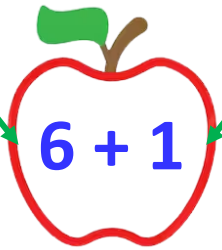

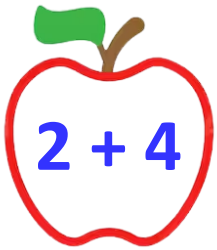

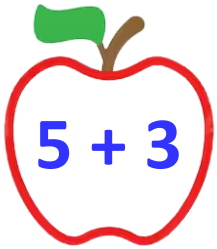

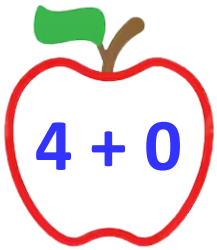

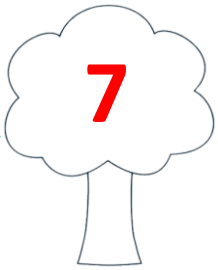

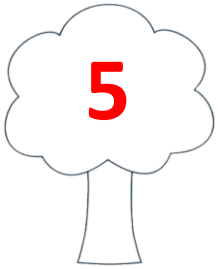

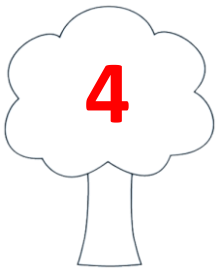

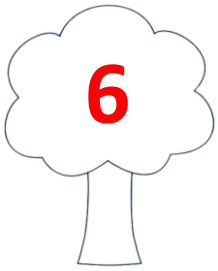

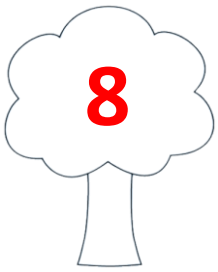