Name: _____ Date: ____ / ____ / _____

Subtract and write the numbers, draw the curve using backward direction

1)

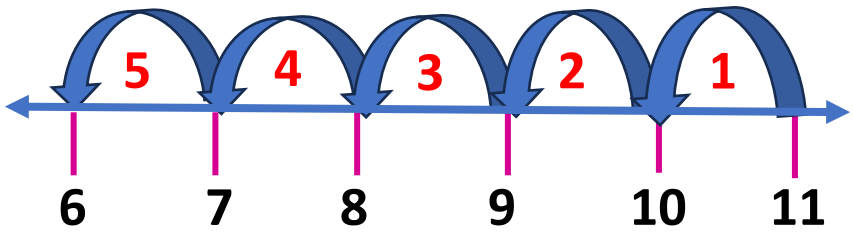

11 - 5 = 6

2)

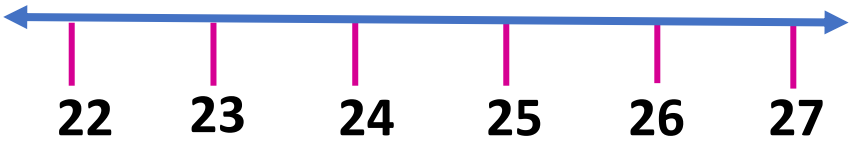

27 - 2 =

3)

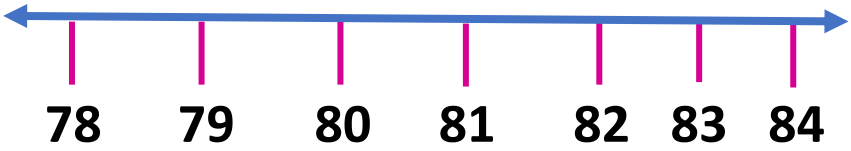

81 - 6 =

4)

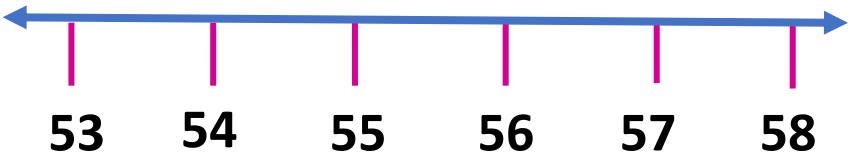

58 - 4 =

5)

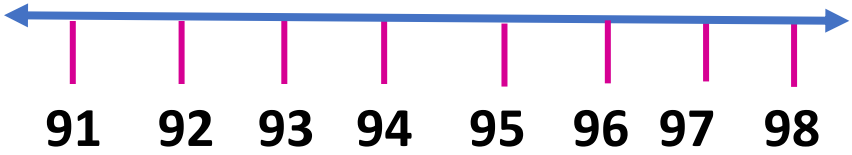

98 - 7 =

Name: _____ Date: ____ / ____ / _____

Subtract and write the numbers, draw the curve using backward direction

6)

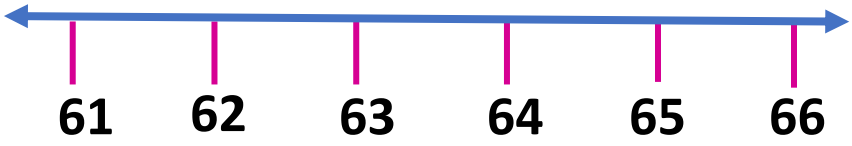

66 - 3 = _____

7)

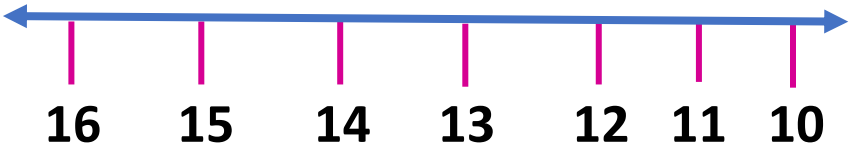

16 - 6 = _____

8)

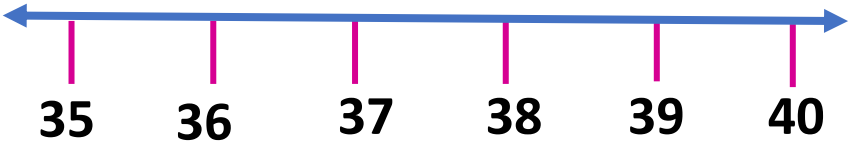

40 - 5 = _____

9)

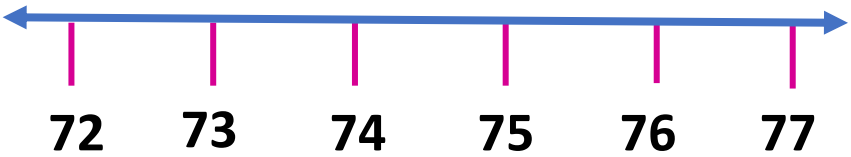

77 - 4 = _____

10)

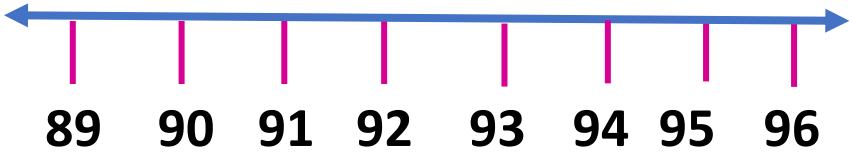

96 - 7 = _____