Name: ..... Date: ____ / ____ / _____

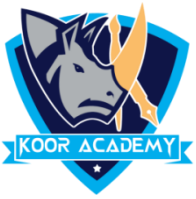

Count the blocks and write the number name

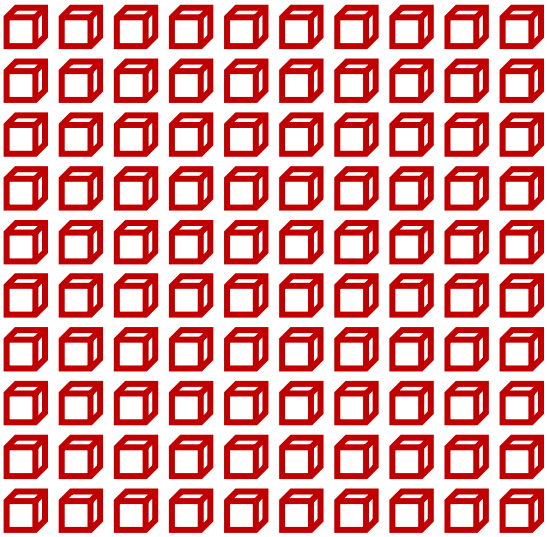

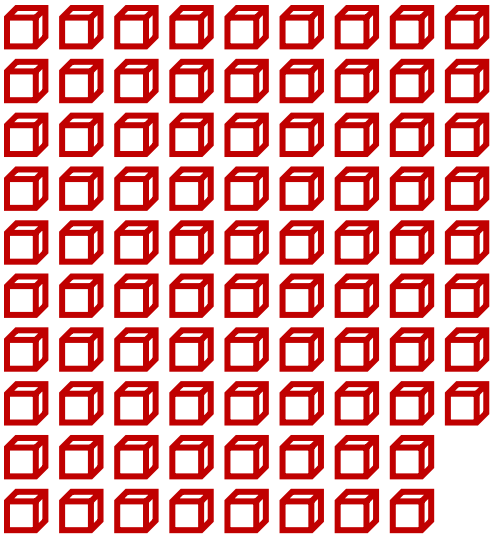

_____ blocks

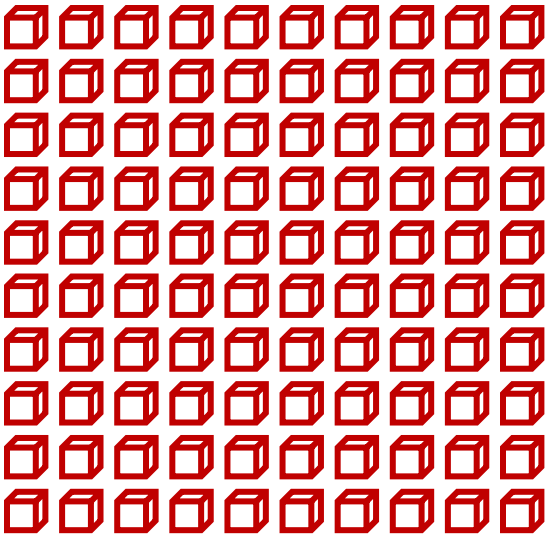

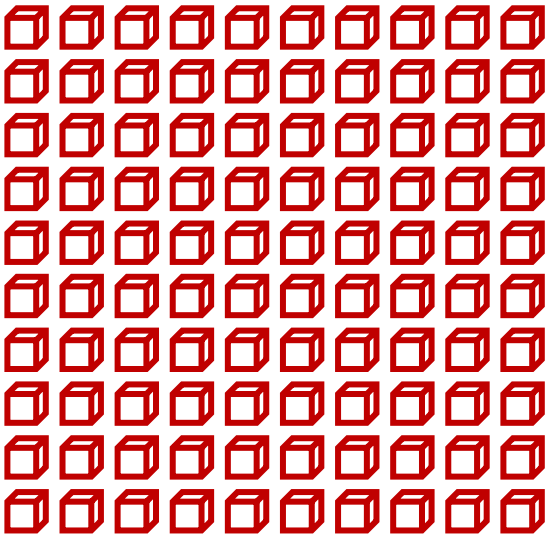

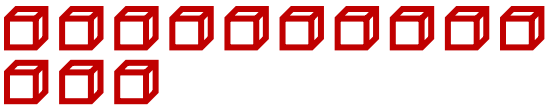

_____ blocks

Name: ..... Date: ____ / ____ / _____

Count the blocks and write the number name

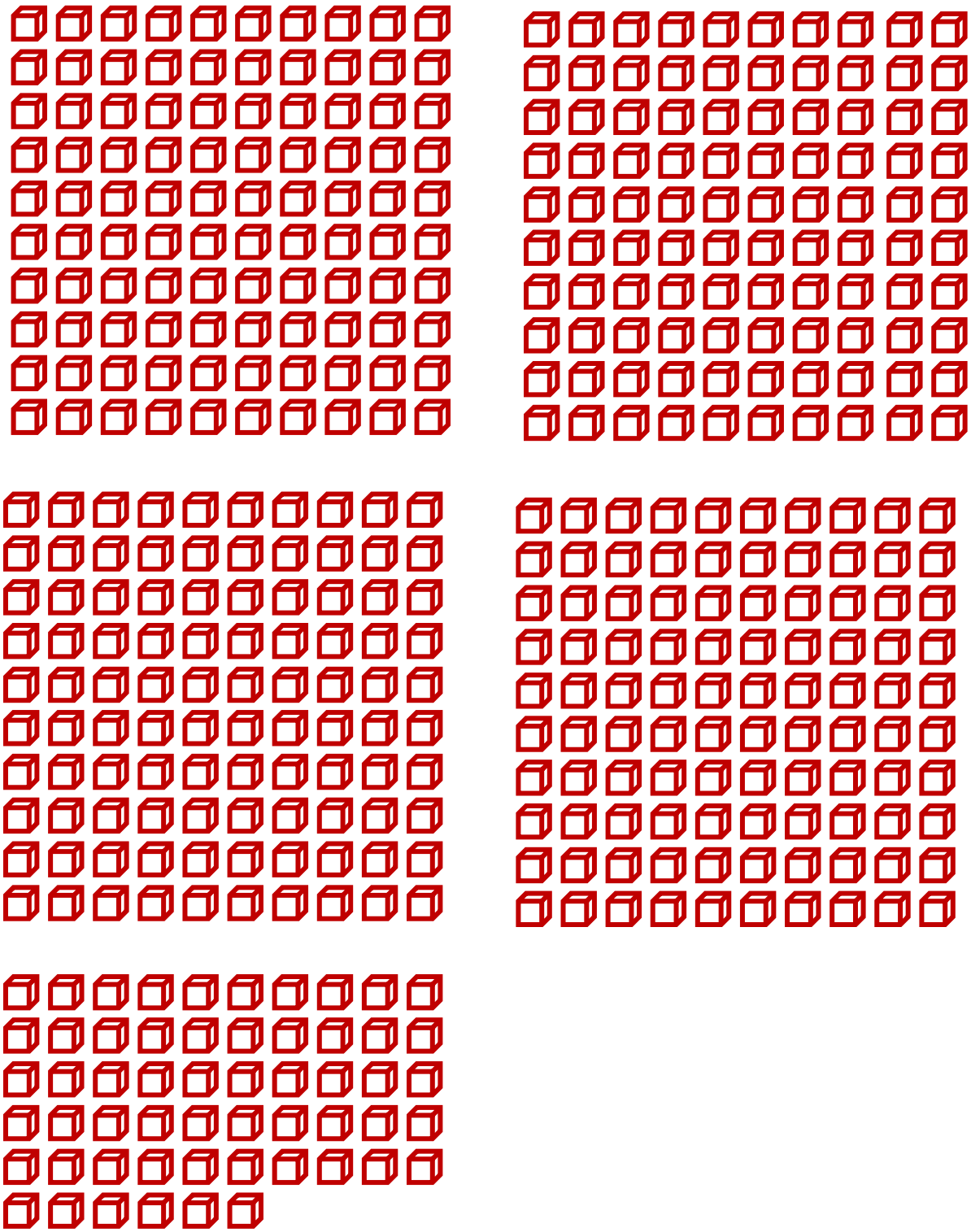

_____ blocks

Name: ..... Date: ____ / ____ / _____

Count the blocks and write the number name

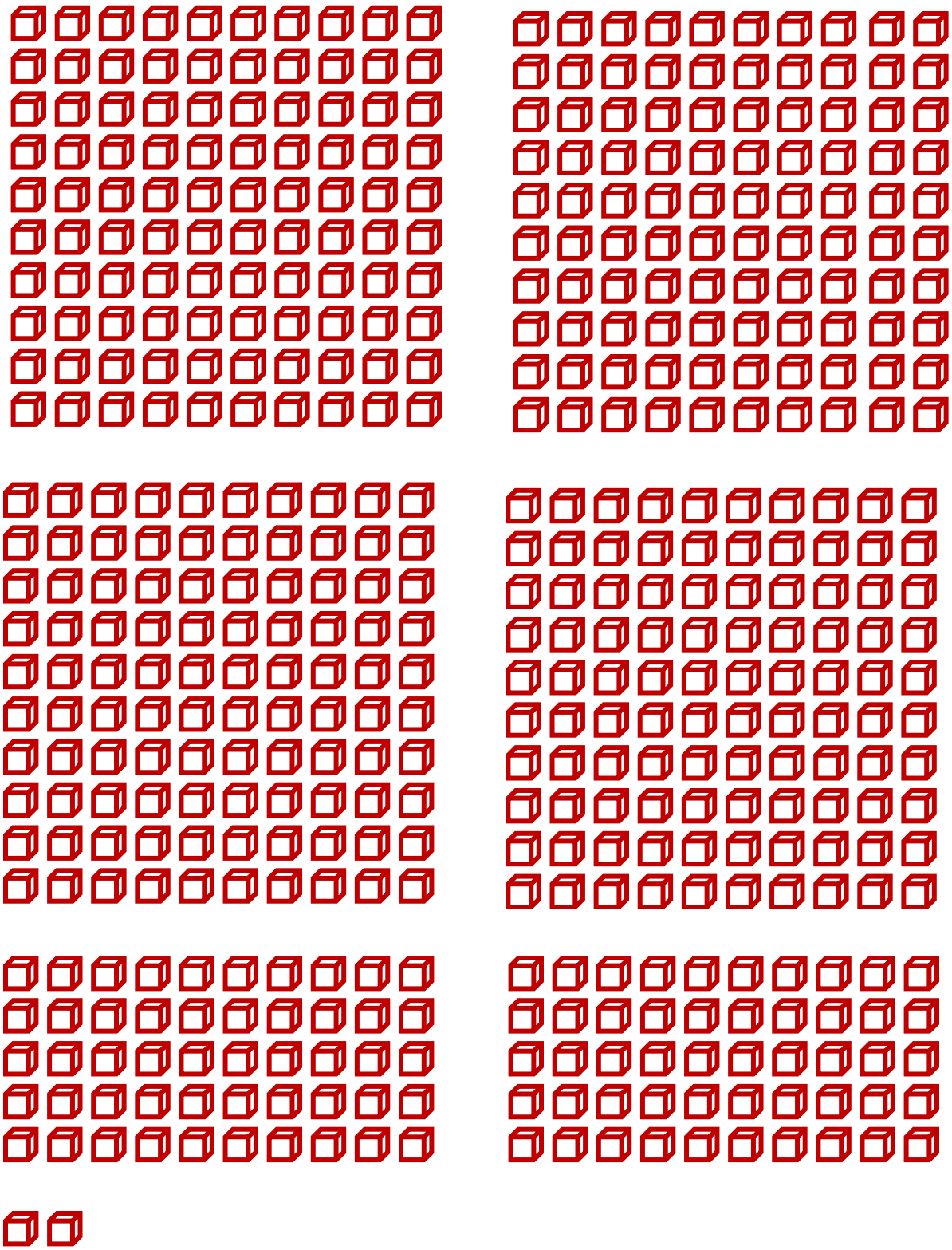

_____ blocks

Name: ..... Date: ____ / ____ / _____

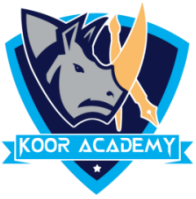

Count the blocks and write the number name

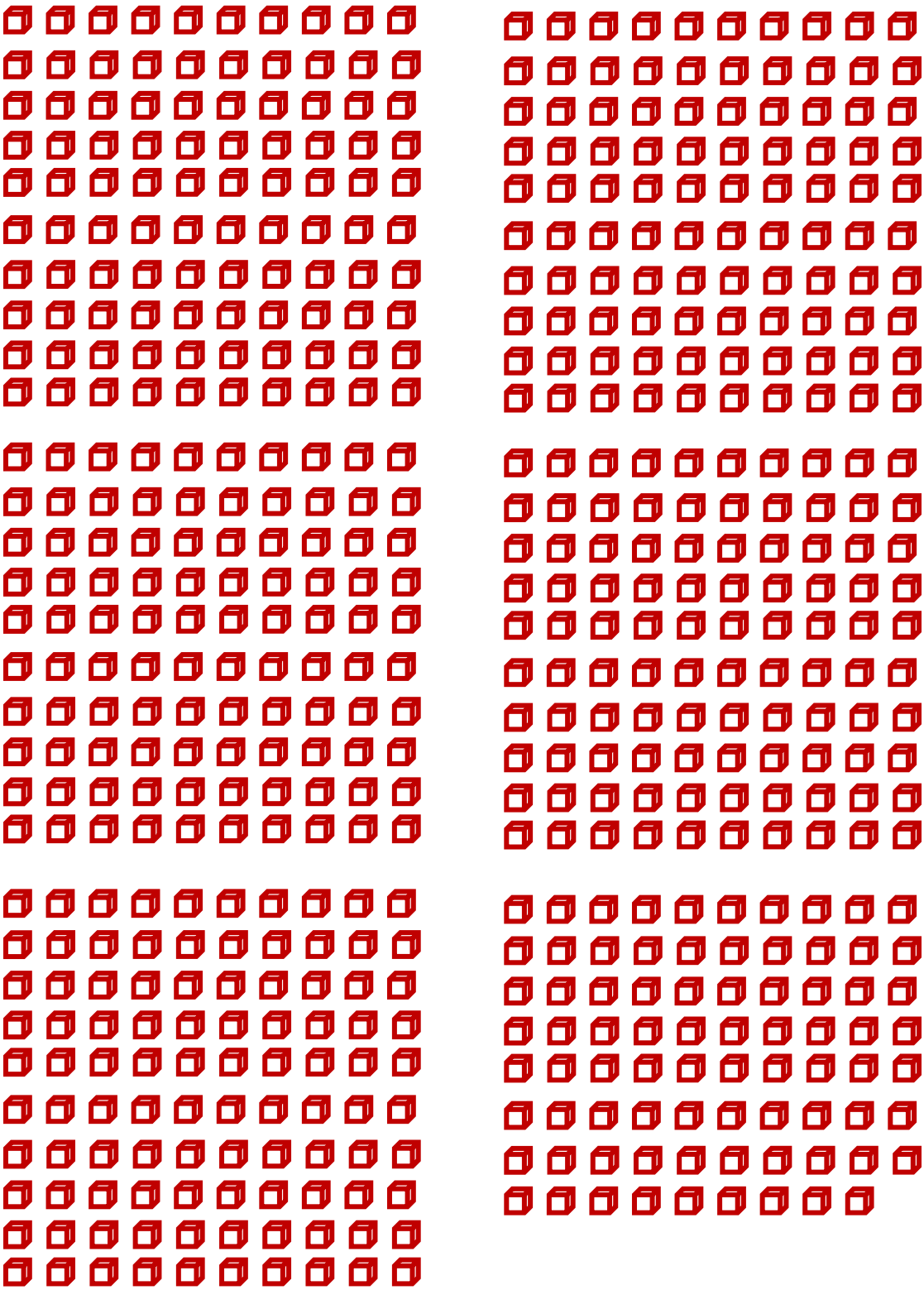

_____ blocks

Name: ..... Date: ____ / ____ / _____

Count the blocks and write the number name

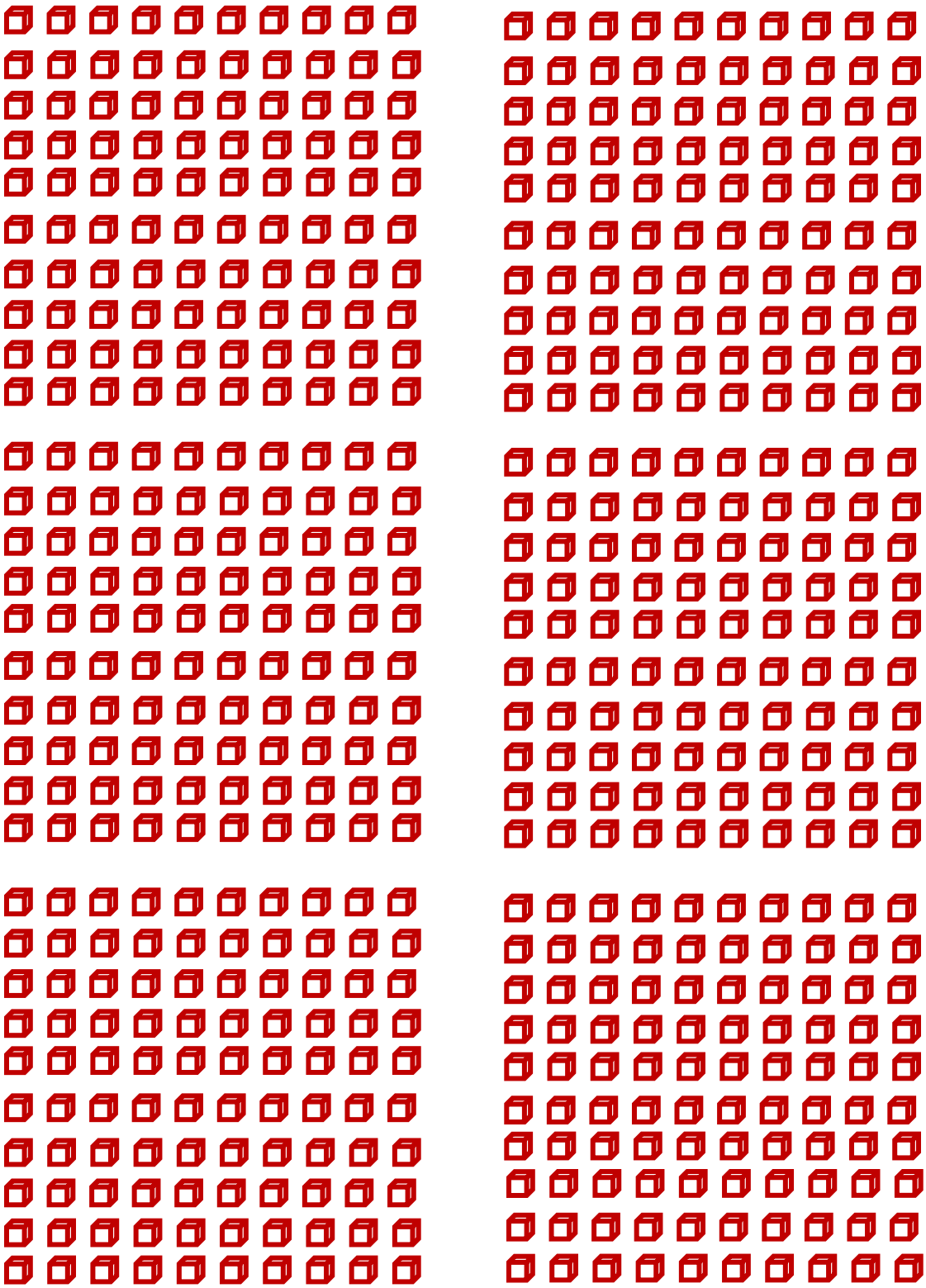

_____ blocks

Name: ..... Date: ____ / ____ / _____

Count the blocks and write the number name

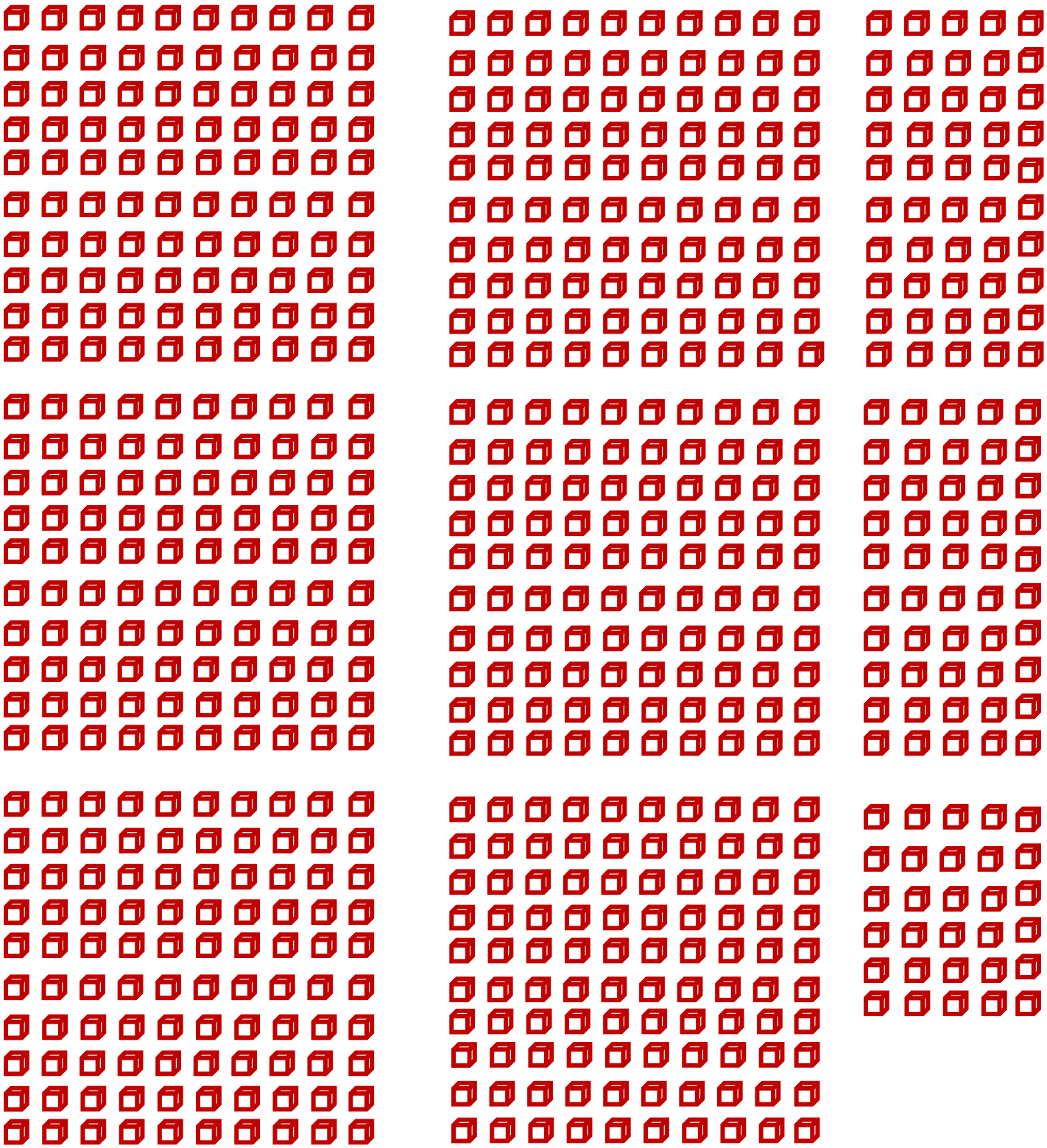

_____ blocks