Name: _____ Date: ____ / ____ / _____

Subtract the given fractions and write down the answers (using cross multiplication method)

1) 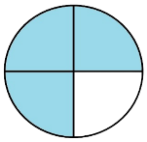 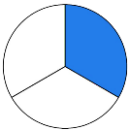 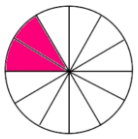

$\frac{3}{4} - \frac{1}{3} = \frac{2}{12}$

2) 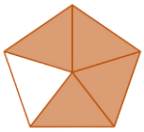 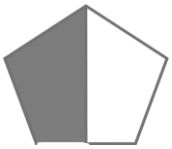 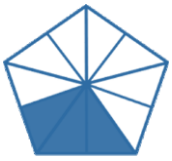

$\frac{4}{5} - \frac{1}{2} =$ ___

3) 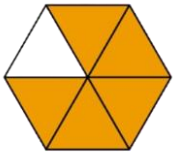 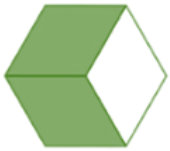 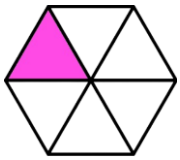

$\frac{5}{6} - \frac{2}{3} =$ ___

4) 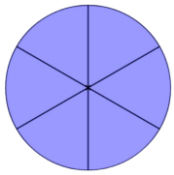 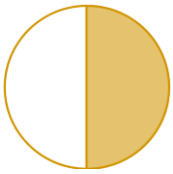 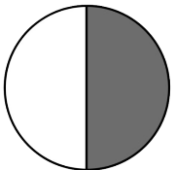

$\frac{6}{6} - \frac{1}{2} =$ ___

5) 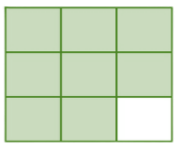 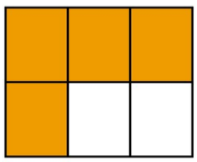 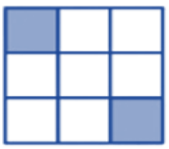

$\frac{8}{9} - \frac{4}{6} =$ ___