Name: _____ Date: ____ / ____ / _____

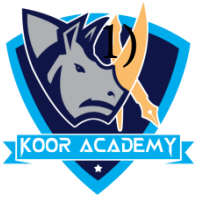

1) Compare faces, edges, vertices of given shapes and circle the correct answer

Circle the shape which more faces.

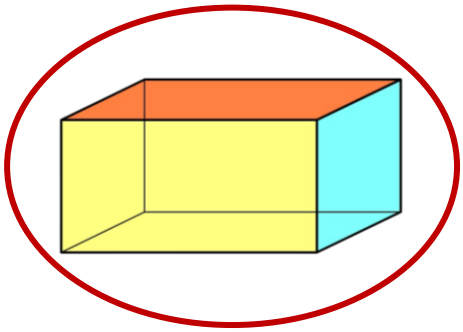

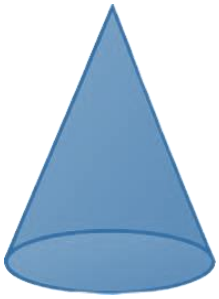

Circle the shape which more edges.

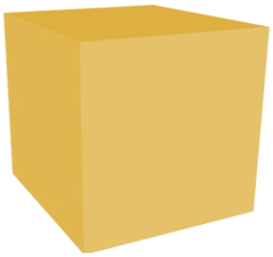

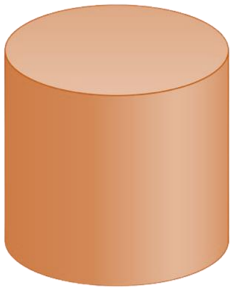

Circle the shape which fewer edges.

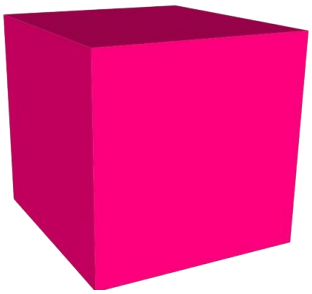

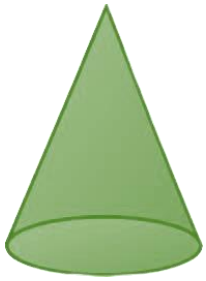

Name: _____ Date: ____ / ____ / _____

1) Compare faces, edges, vertices of given shapes and circle the correct answer

Circle the shape which fewer faces.

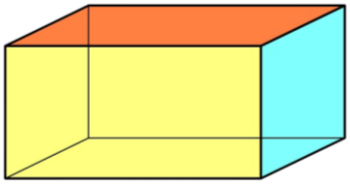

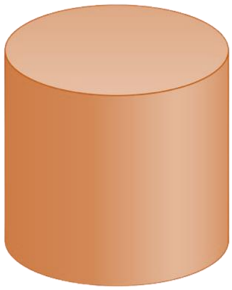

Circle the shape which more vertices.

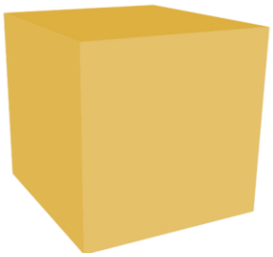

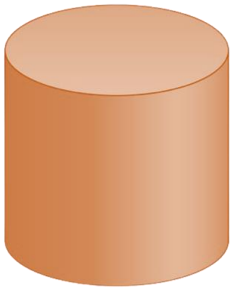

Circle the shape which fewer vertices.

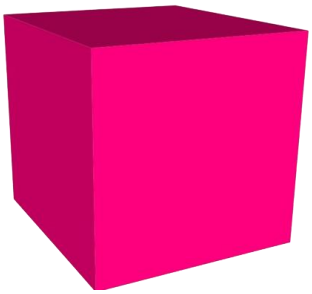

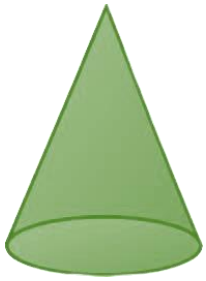