Name: _____ Date: ____ / ____ / _____

See the objects, subtract the given numbers and write the answer

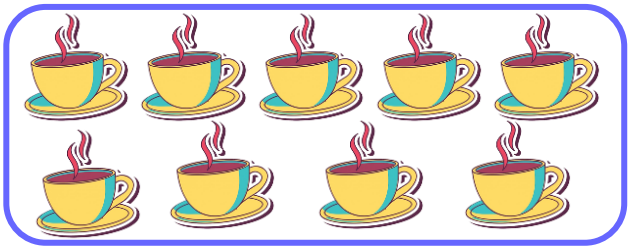

09 –

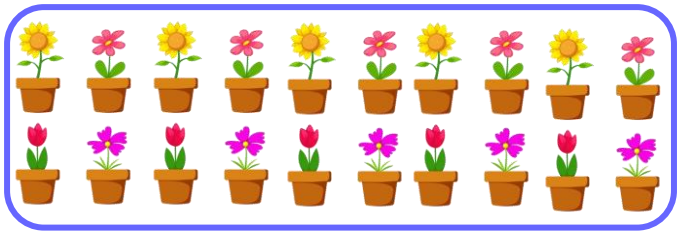

05 = 04

20 – 12 =

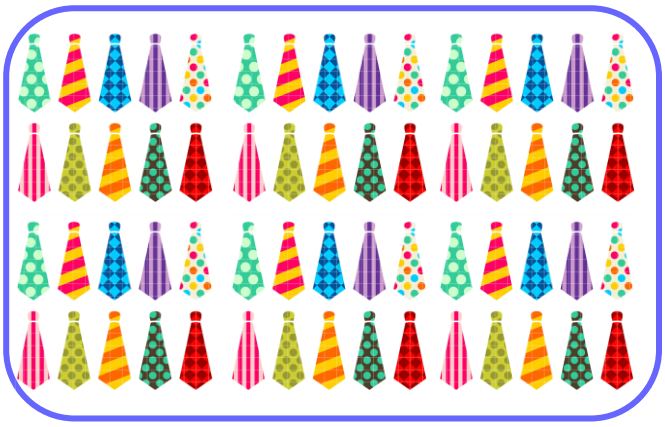

60 – 30 =

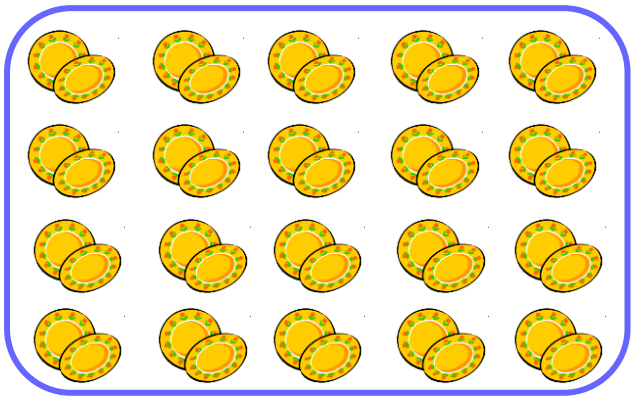

40 – 07 =

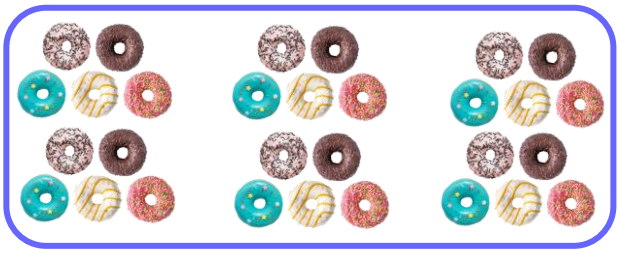

30 – 09 =

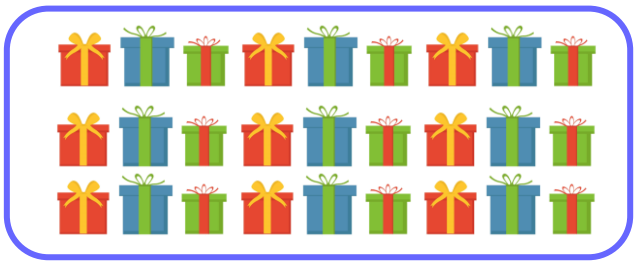

27 – 13 =

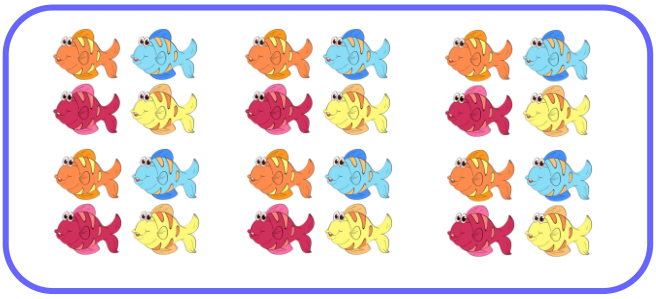

24 – 15 =

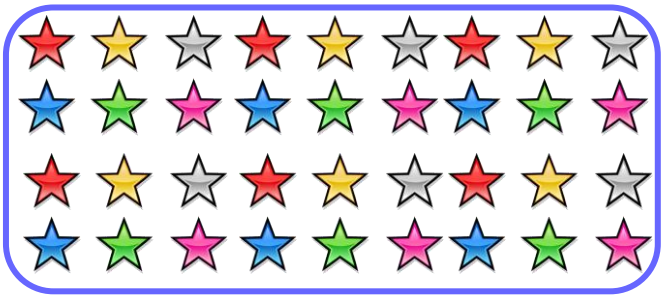

36 – 05 =