Name: ..... Date: ____ / ____ / _____

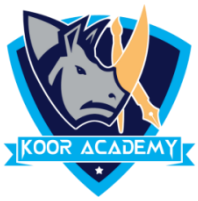


# Count and write the number of objects in each group

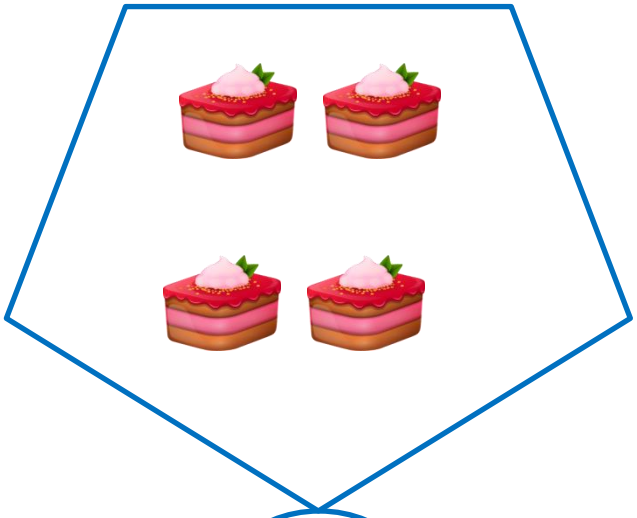

4

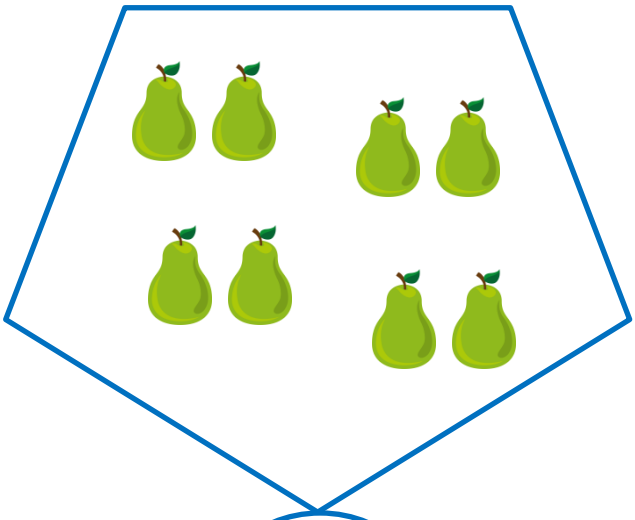

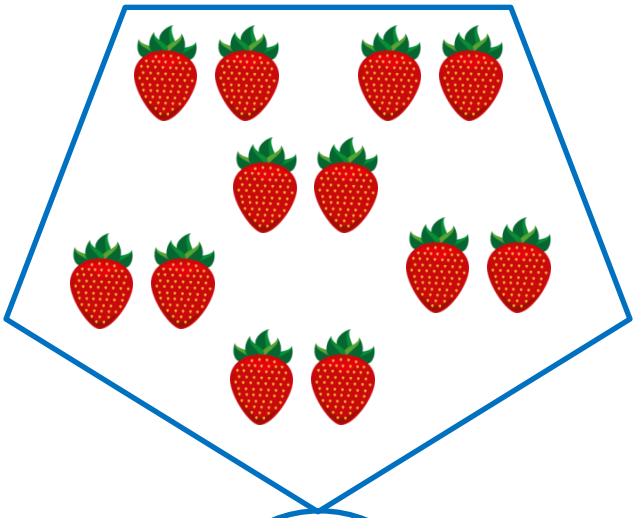

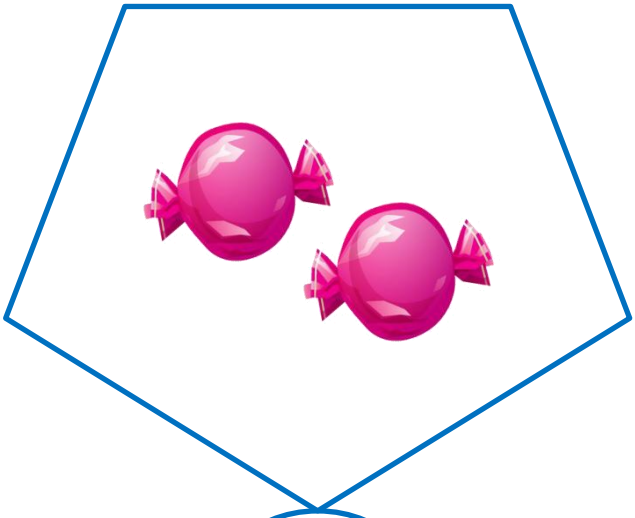

Name: .....  Date: ____ / ____ / _____

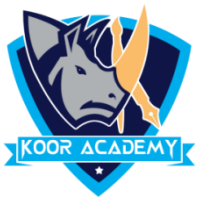


# Count and write the number of objects in each group

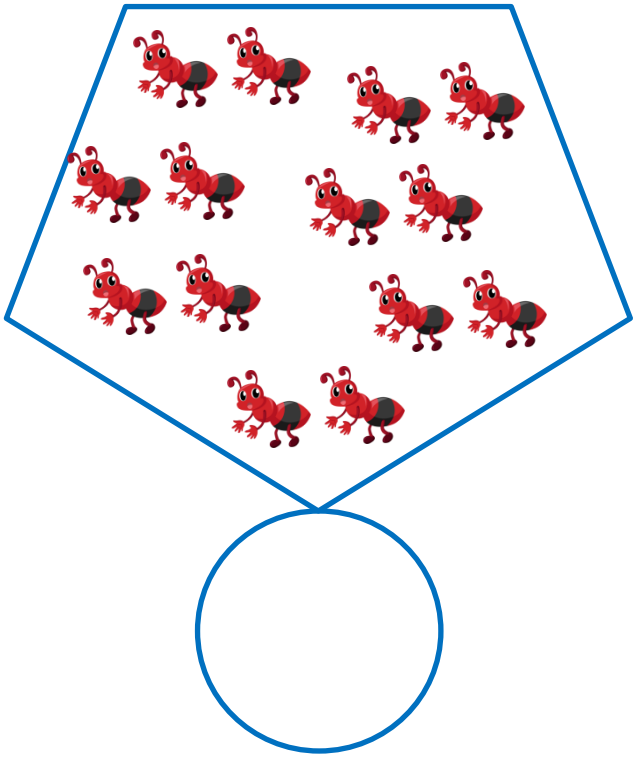

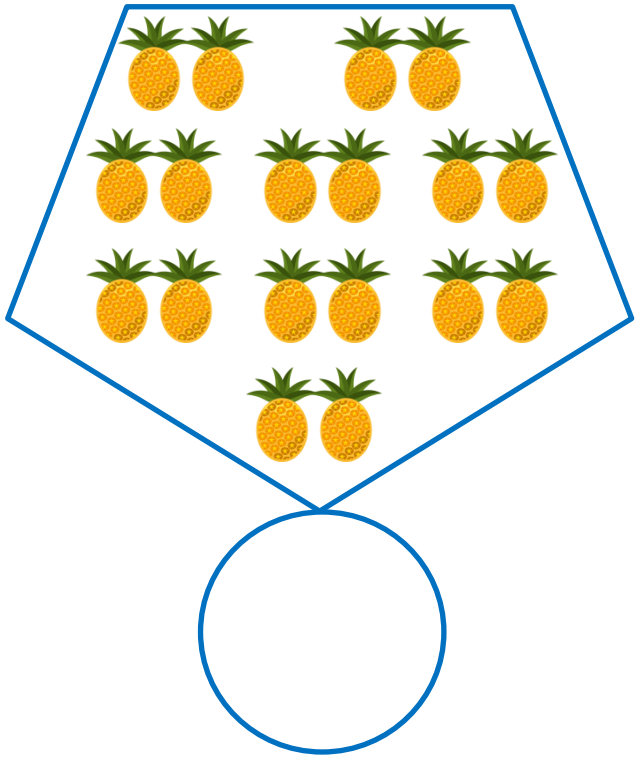

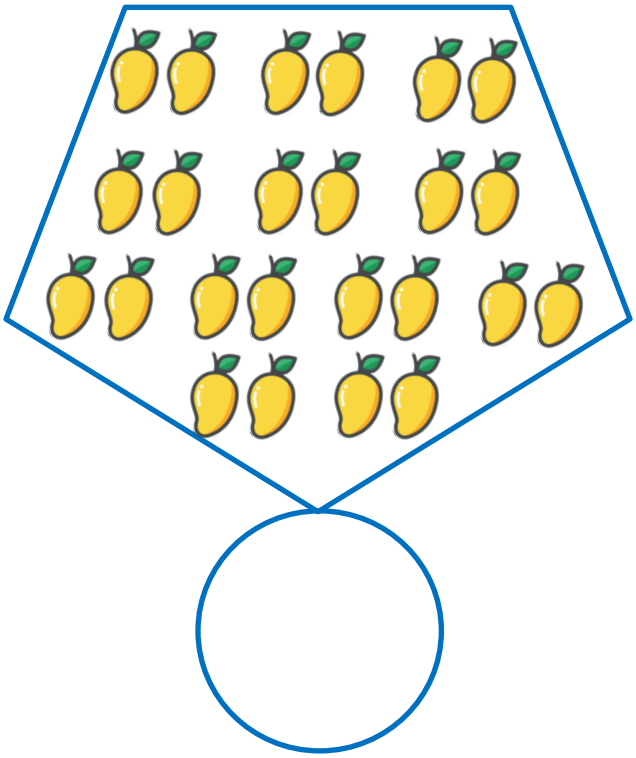

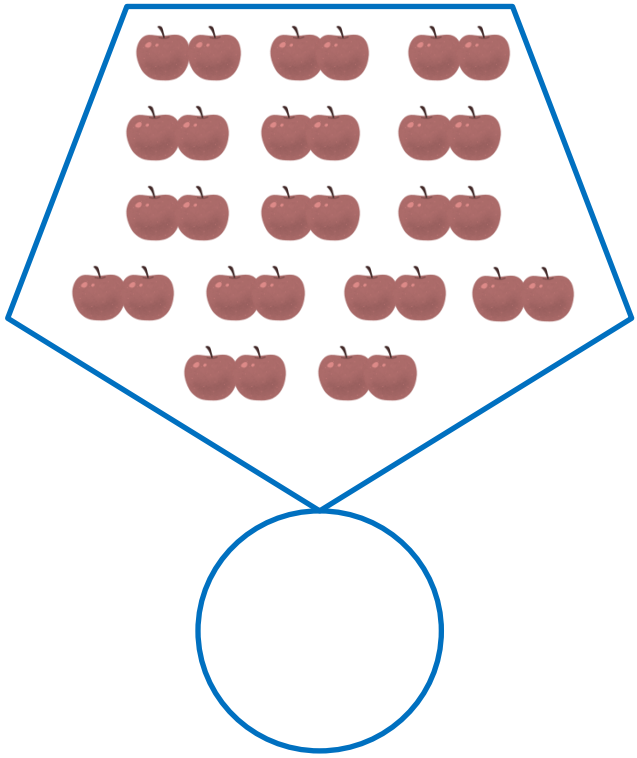



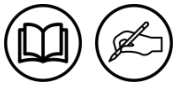