Name: ..... Date: ____ / ____ / _____

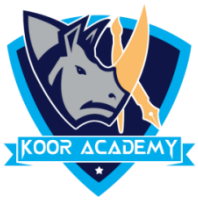

Count and write the number of objects

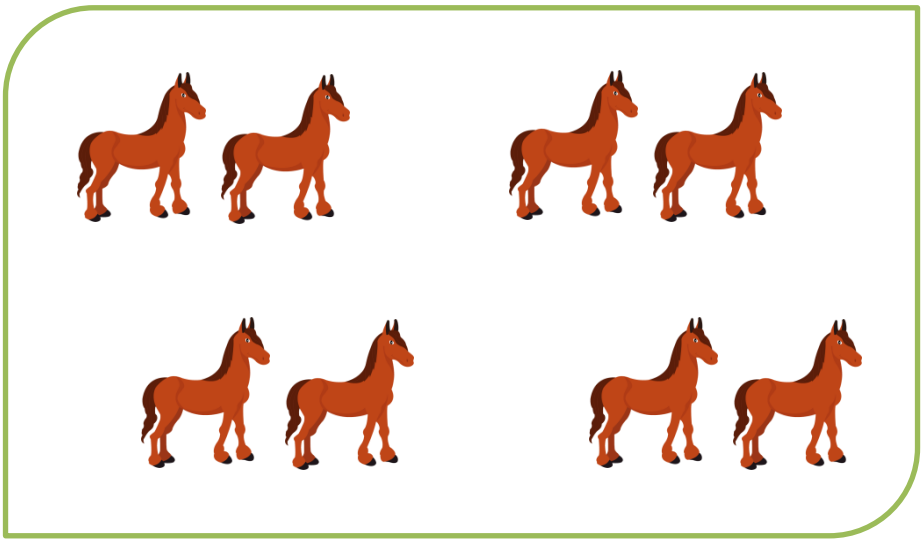

How many ?

8

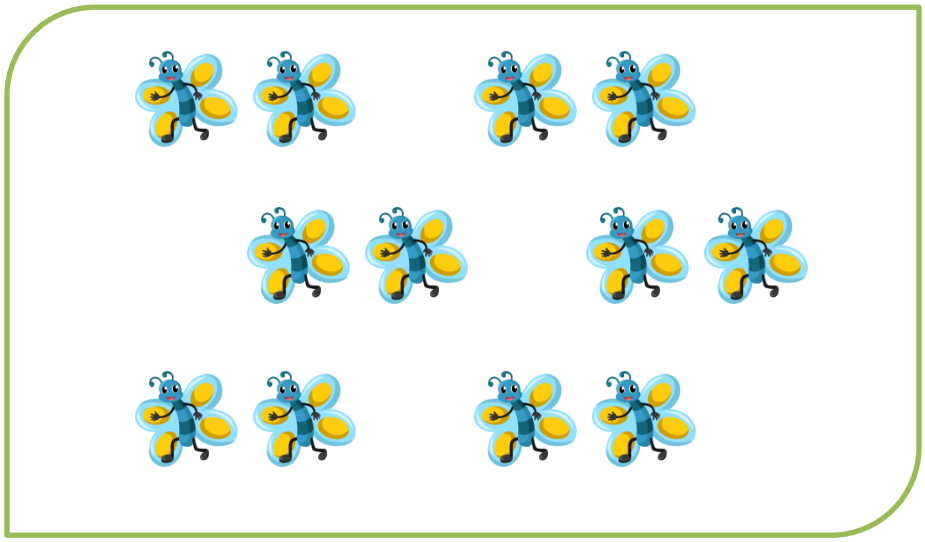

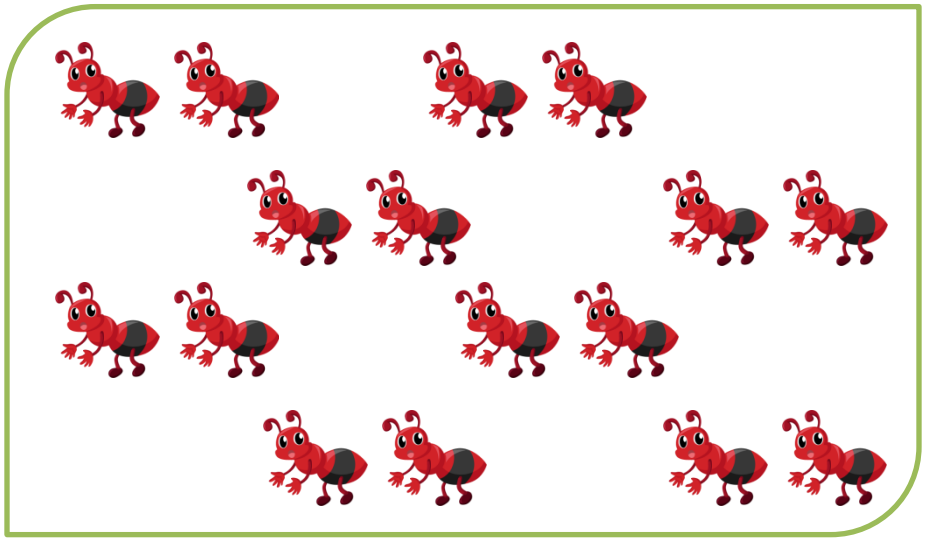

How many ?

How many ?

Name: ..... Date: ____ / ____ / _____

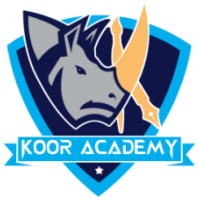

Count and write the number of objects

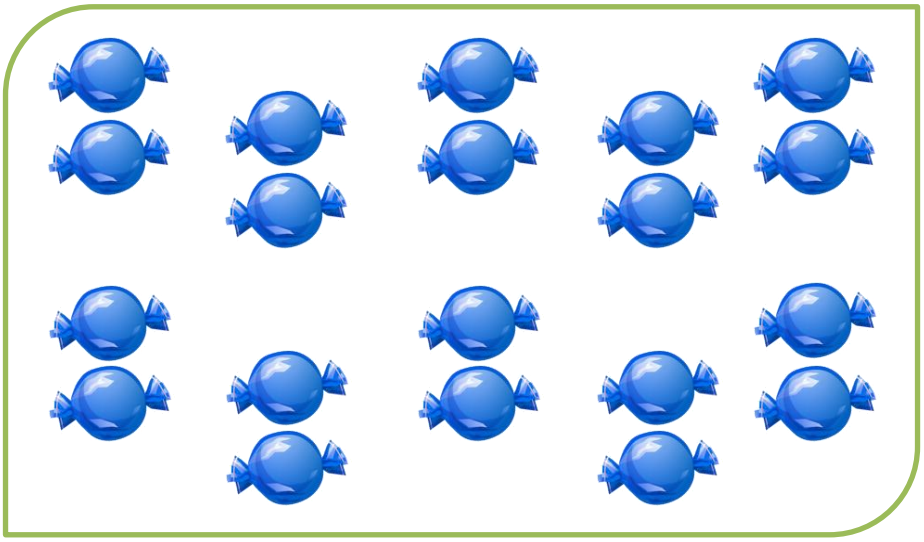

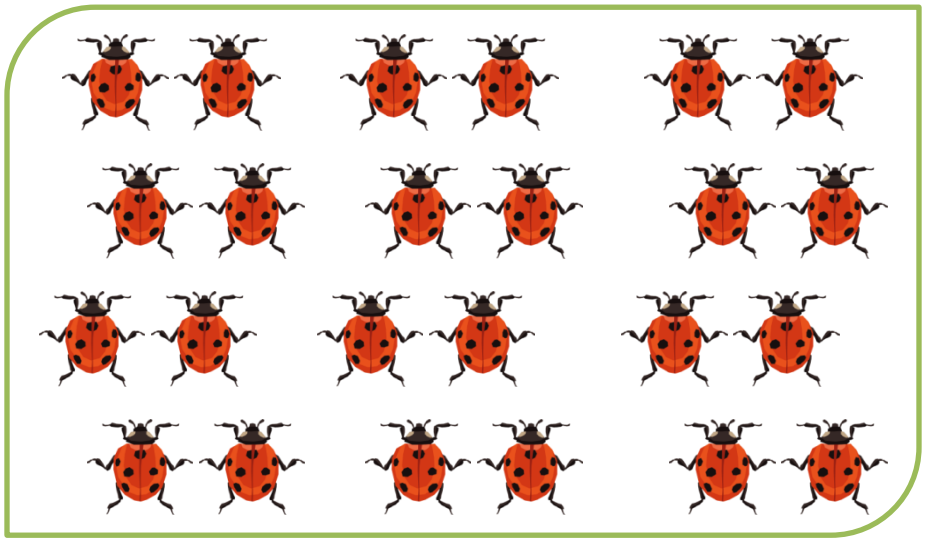

How many ?

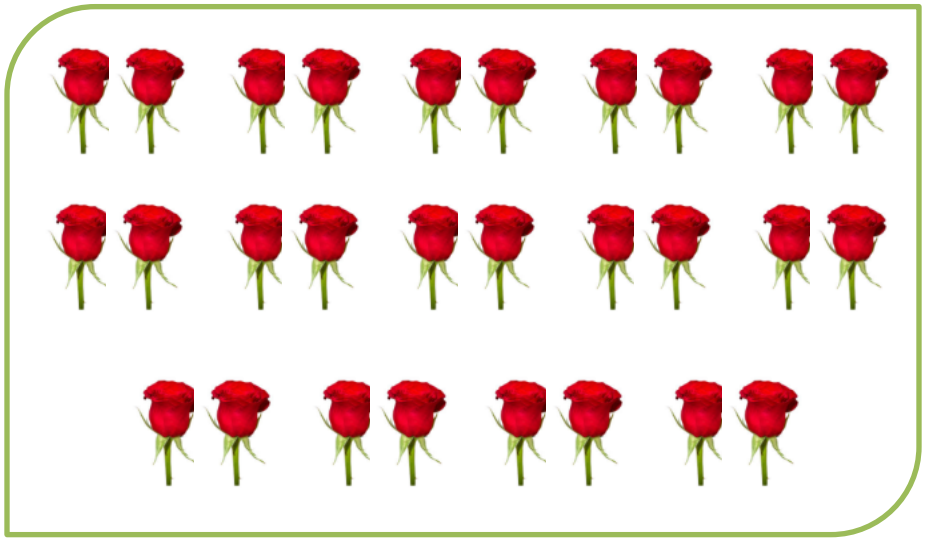

How many ?

How many ?